Hvad er klokken? Navn:_____ Klasse:_____

Se hvad klokken er under urene - tegn derefter de rigtige visere.

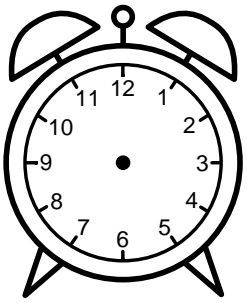

03:30

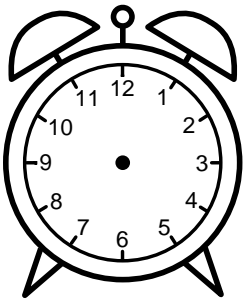

05:30

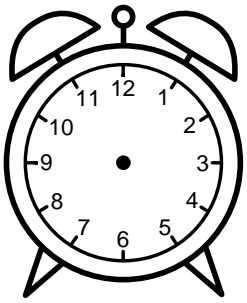

12:30

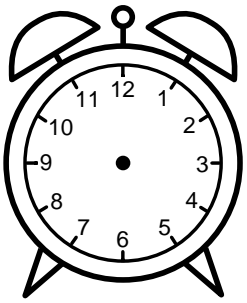

11:00

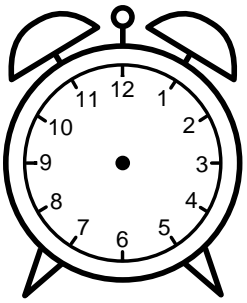

11:30

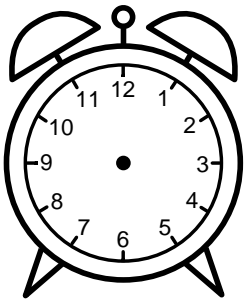

06:00

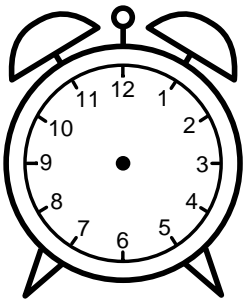

04:00

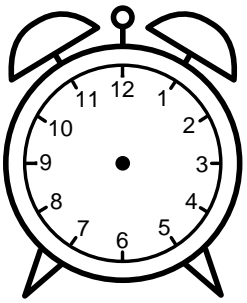

03:00

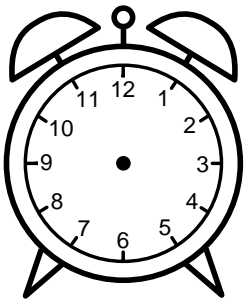

08:30

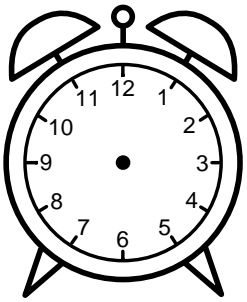

02:30

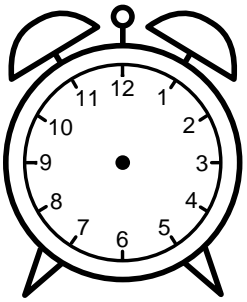

01:30

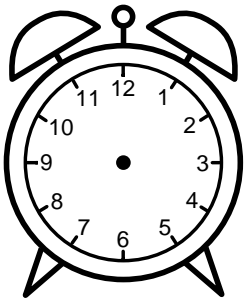

04:30

Hvad er klokken? Navn:_____ Klasse:_____

Se hvad klokken er under urene - tegn derefter de rigtige visere.

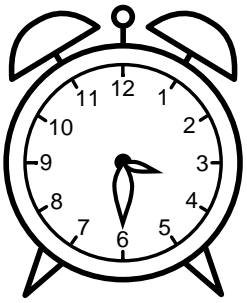

03:30

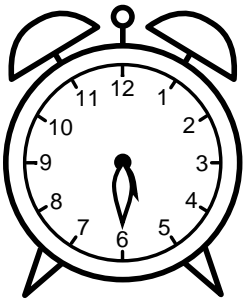

05:30

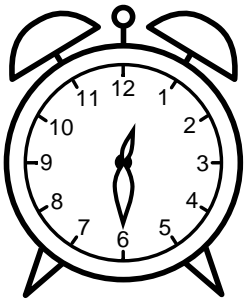

12:30

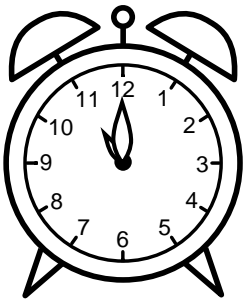

11:00

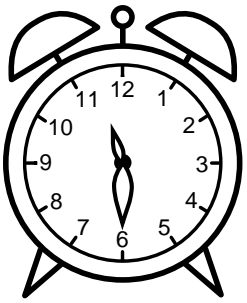

11:30

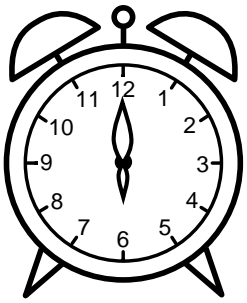

06:00

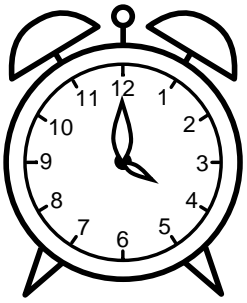

04:00

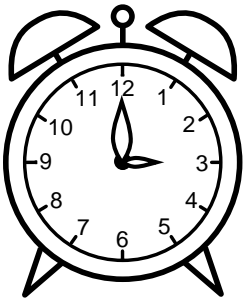

03:00

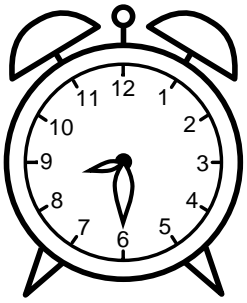

08:30

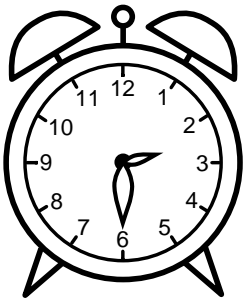

02:30

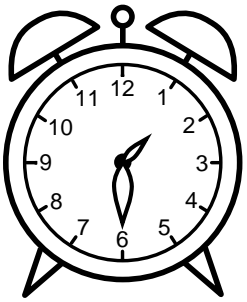

01:30

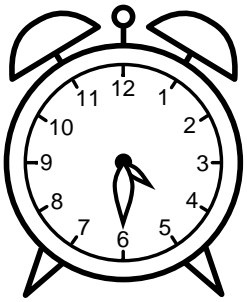

04:30