Hvad er klokken? Navn:_____ Klasse:_____

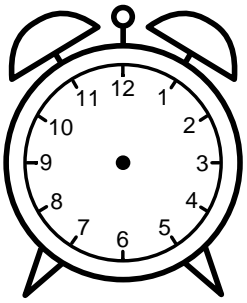

Se hvad klokken er under urene - tegn derefter de rigtige visere.

05:45

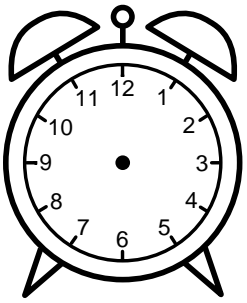

06:15

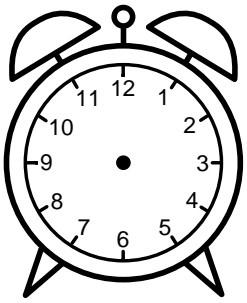

03:15

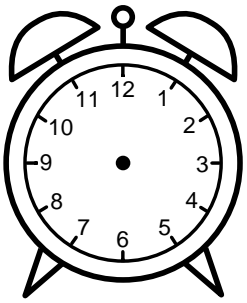

07:15

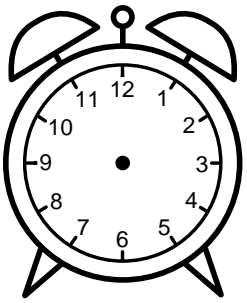

11:45

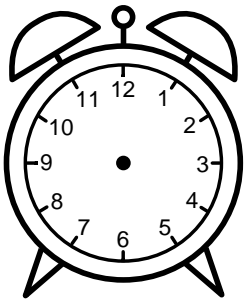

12:15

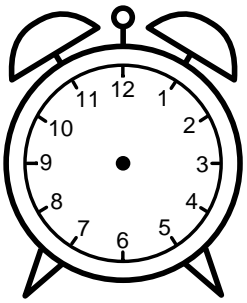

02:45

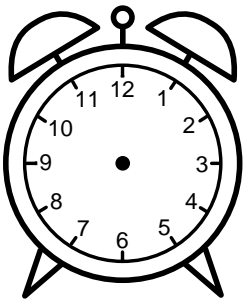

08:15

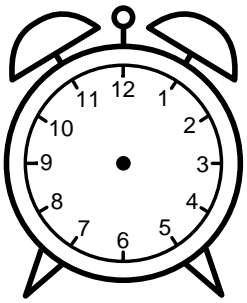

01:45

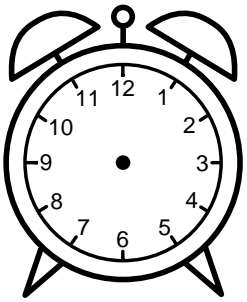

04:15

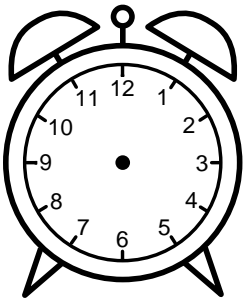

02:15

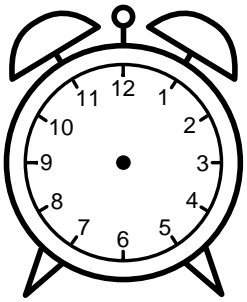

01:15

Hvad er klokken? Navn:_____ Klasse:_____

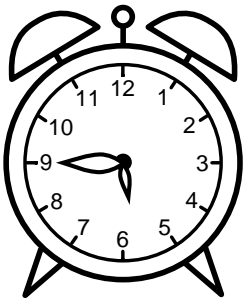

Se hvad klokken er under urene - tegn derefter de rigtige visere.

05:45

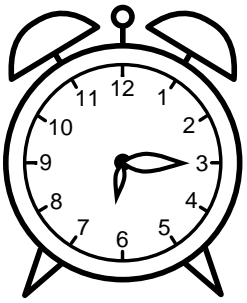

06:15

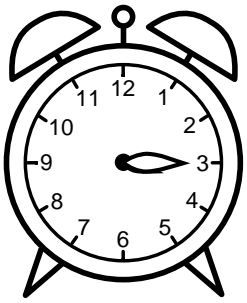

03:15

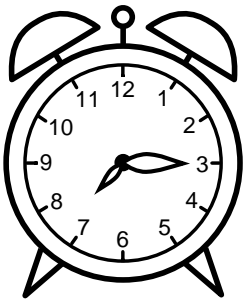

07:15

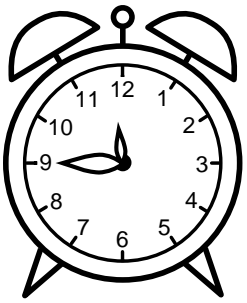

11:45

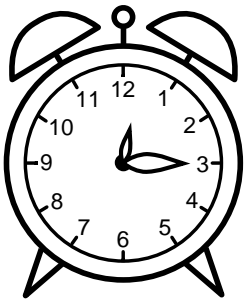

12:15

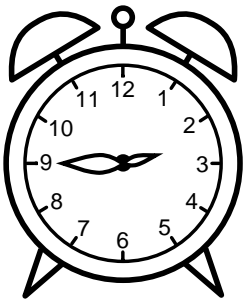

02:45

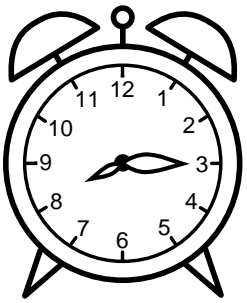

08:15

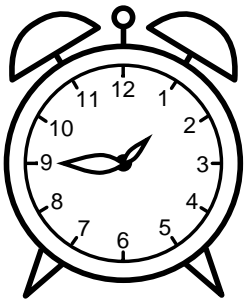

01:45

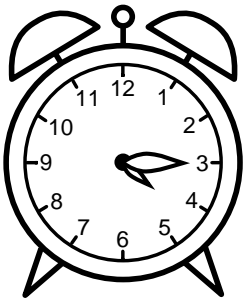

04:15

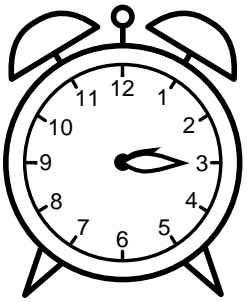

02:15

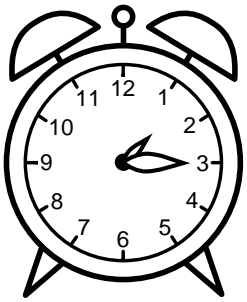

01:15