Hvad er klokken? Navn:_____ Klasse:_____

Se hvad klokken er under urene - tegn derefter de rigtige visere.

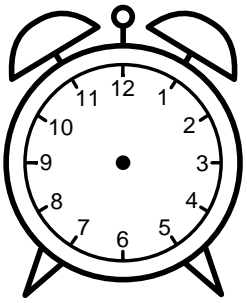

10:30

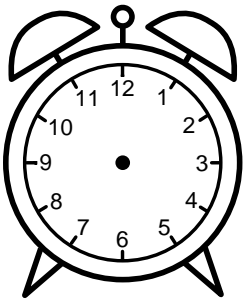

12:30

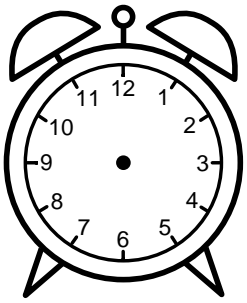

01:30

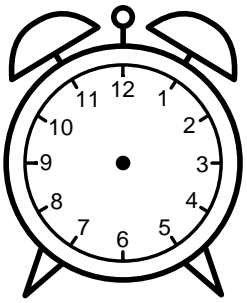

03:00

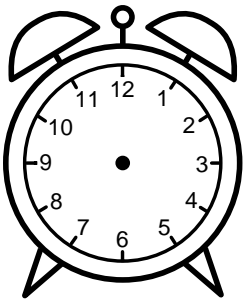

08:30

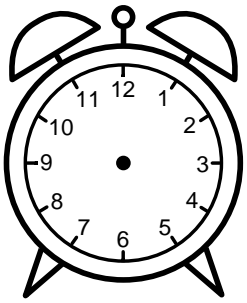

10:00

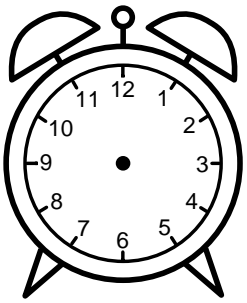

09:00

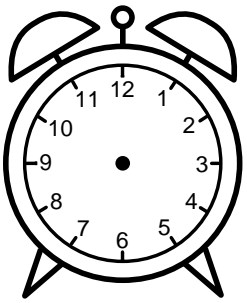

12:00

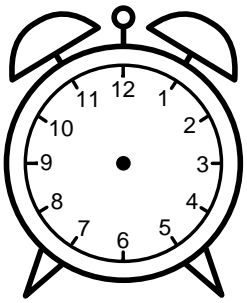

11:00

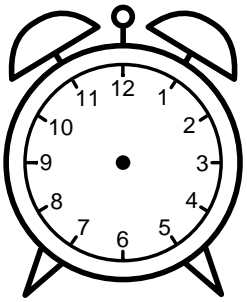

09:30

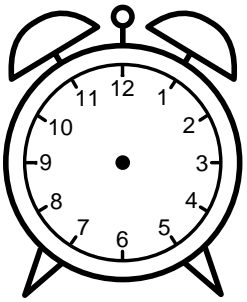

07:30

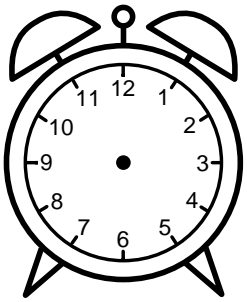

05:30

Hvad er klokken? Navn:_____ Klasse:_____

Se hvad klokken er under urene - tegn derefter de rigtige visere.

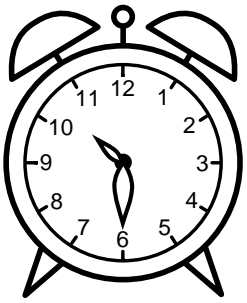

10:30

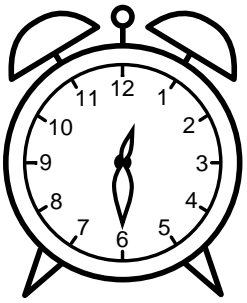

12:30

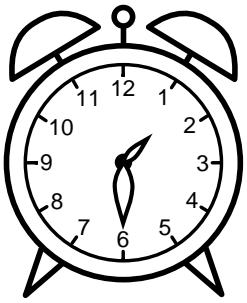

01:30

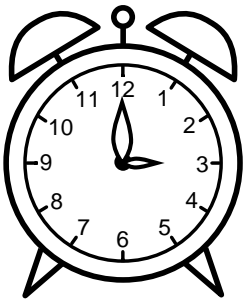

03:00

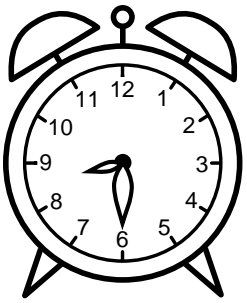

08:30

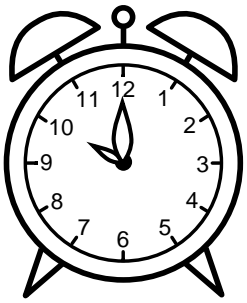

10:00

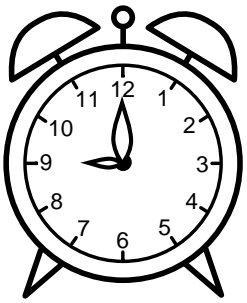

09:00

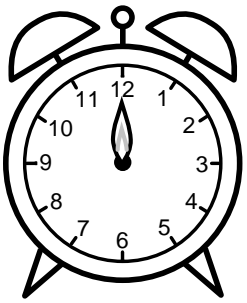

12:00

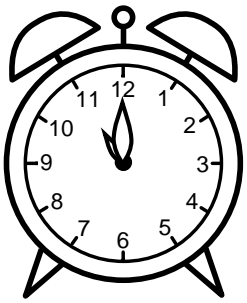

11:00

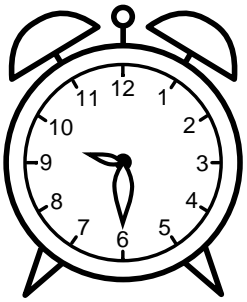

09:30

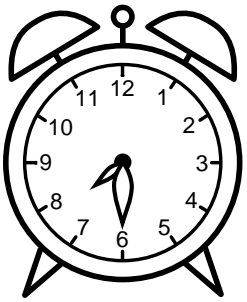

07:30

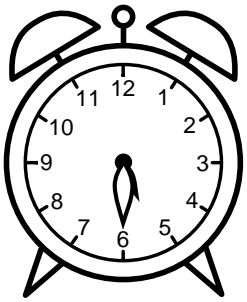

05:30