Hvad er klokken? Navn:_____ Klasse:_____

Se hvad klokken er under urene - tegn derefter de rigtige visere.

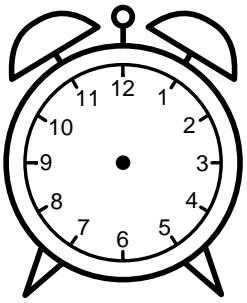

04:00

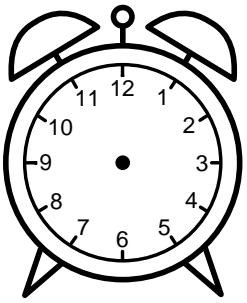

09:15

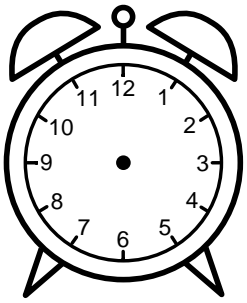

06:45

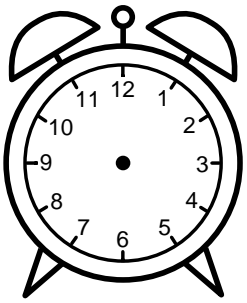

03:30

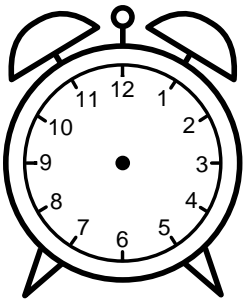

07:15

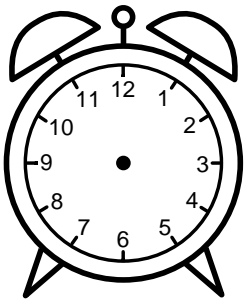

10:45

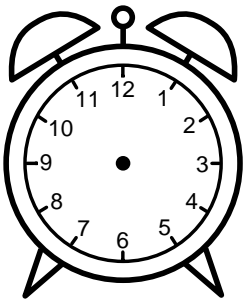

03:45

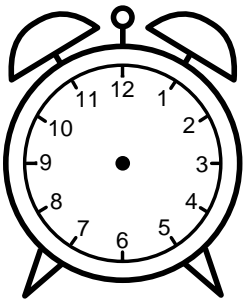

02:30

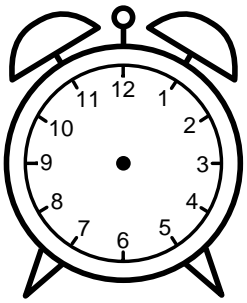

12:15

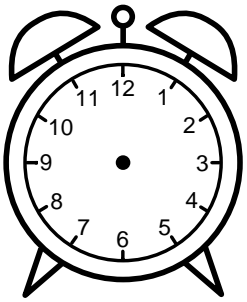

07:45

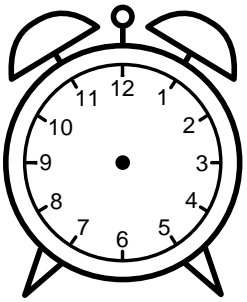

11:30

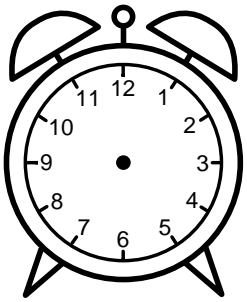

01:30

Hvad er klokken? Navn:_____ Klasse:_____

Se hvad klokken er under urene - tegn derefter de rigtige visere.

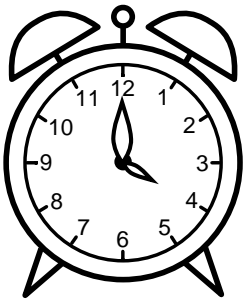

04:00

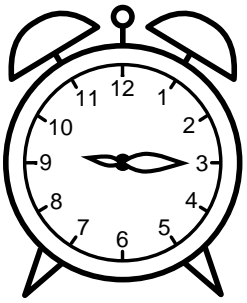

09:15

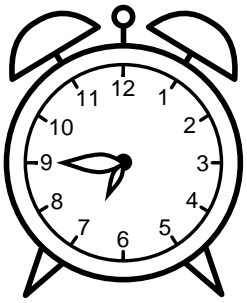

06:45

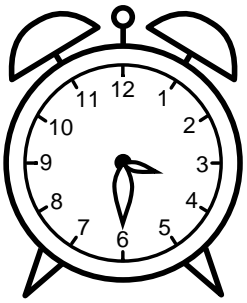

03:30

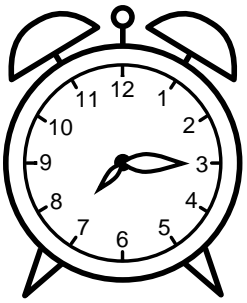

07:15

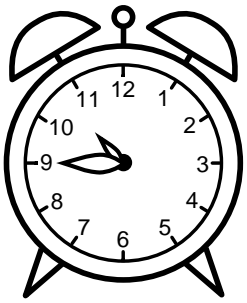

10:45

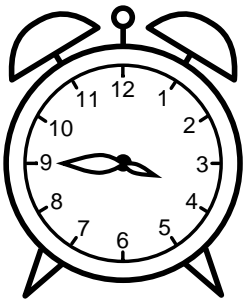

03:45

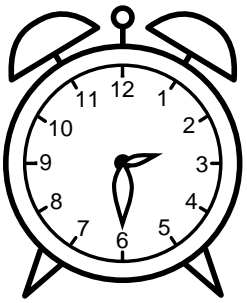

02:30

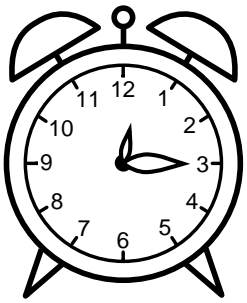

12:15

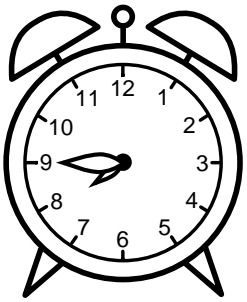

07:45

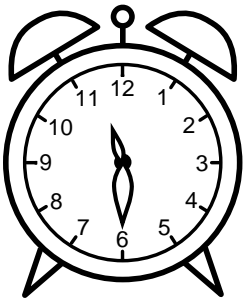

11:30

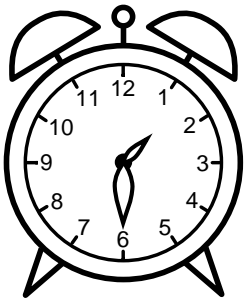

01:30