Hvad er klokken? Navn:_____ Klasse:_____

Se hvad klokken er under urene - tegn derefter de rigtige visere.

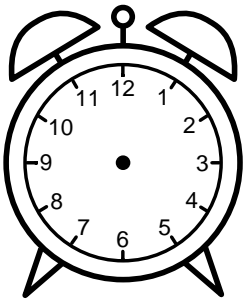

11:00

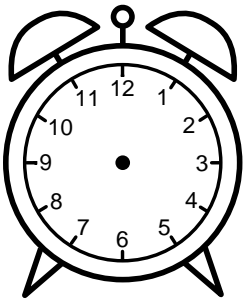

07:00

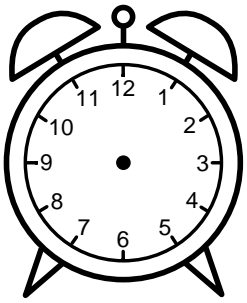

01:00

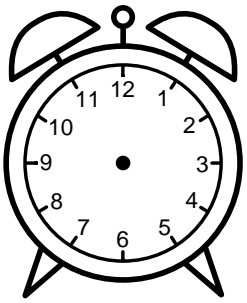

10:00

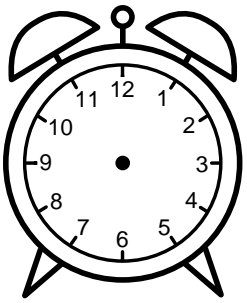

03:30

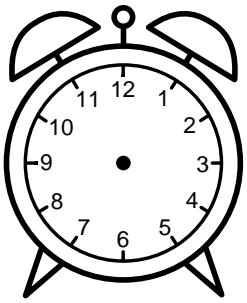

08:00

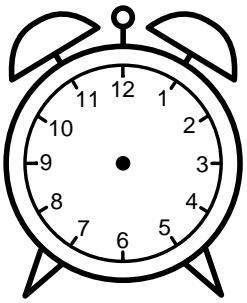

05:30

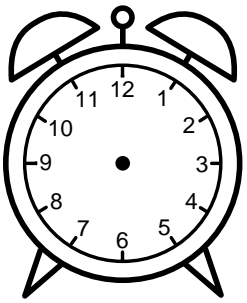

09:30

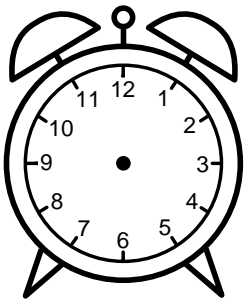

01:30

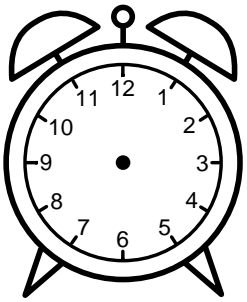

10:30

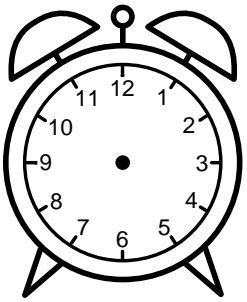

12:30

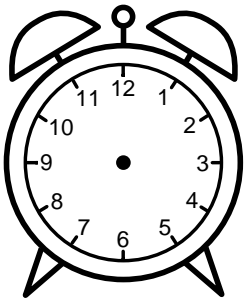

03:00

Hvad er klokken? Navn:_____ Klasse:_____

Se hvad klokken er under urene - tegn derefter de rigtige visere.

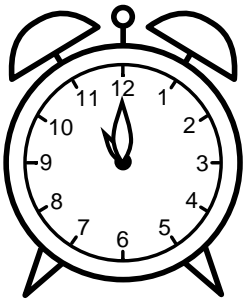

11:00

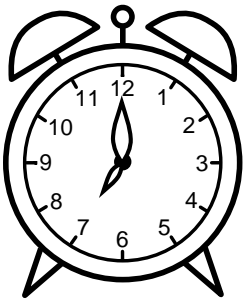

07:00

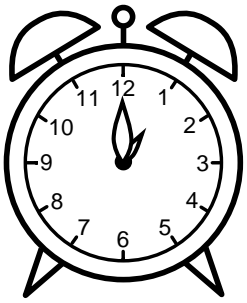

01:00

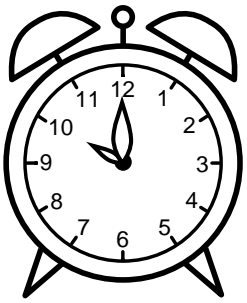

10:00

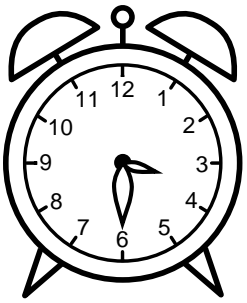

03:30

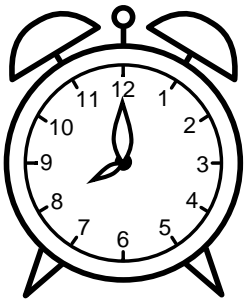

08:00

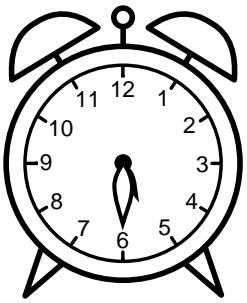

05:30

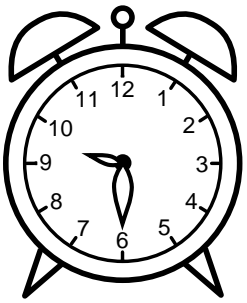

09:30

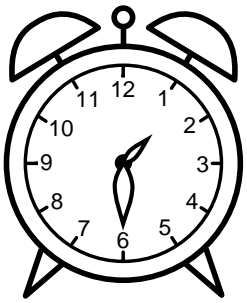

01:30

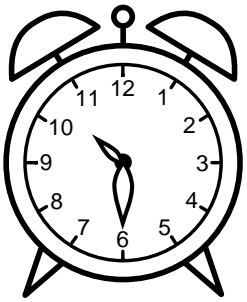

10:30

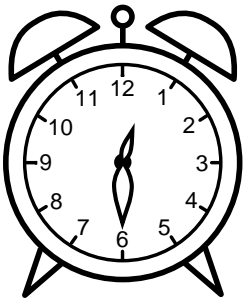

12:30

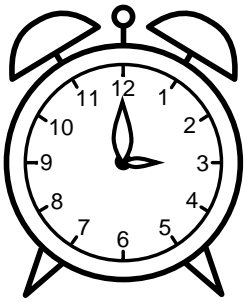

03:00