Hvad er klokken? Navn:_____ Klasse:_____

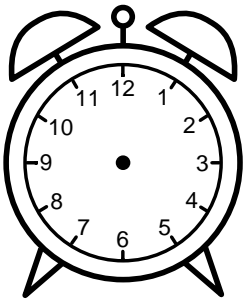

Se hvad klokken er under urene - tegn derefter de rigtige visere.

06:15

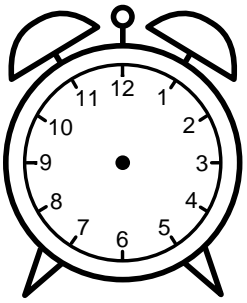

08:15

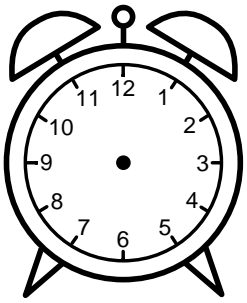

04:15

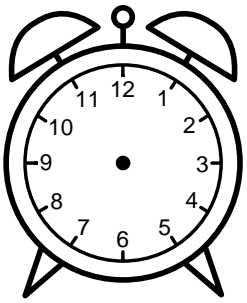

12:15

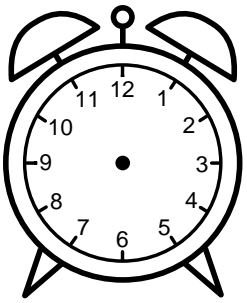

03:45

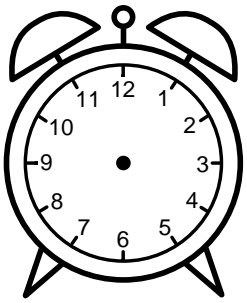

02:45

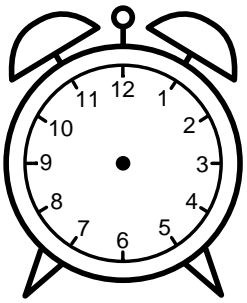

07:15

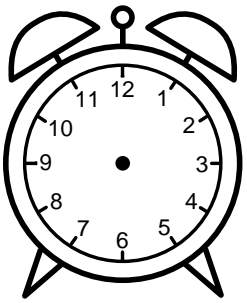

12:45

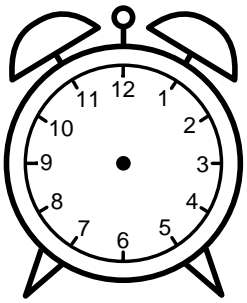

07:45

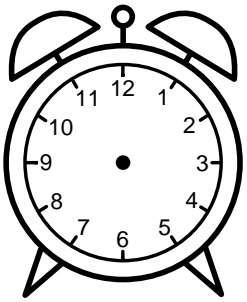

10:15

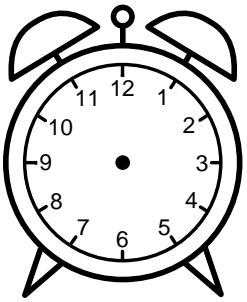

09:15

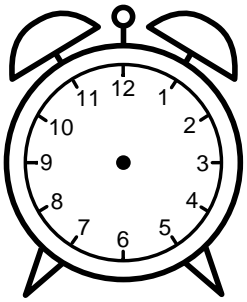

03:15

Hvad er klokken? Navn:_____ Klasse:_____

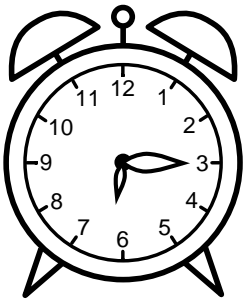

Se hvad klokken er under urene - tegn derefter de rigtige visere.

06:15

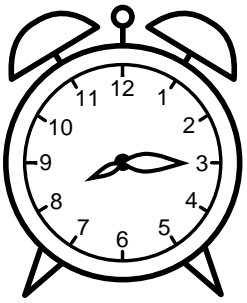

08:15

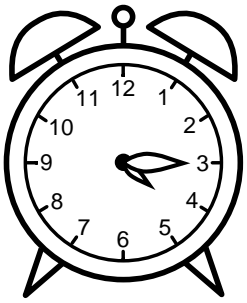

04:15

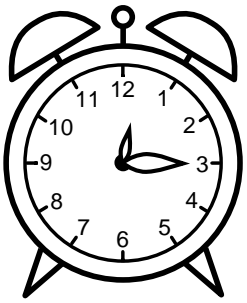

12:15

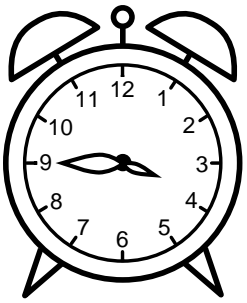

03:45

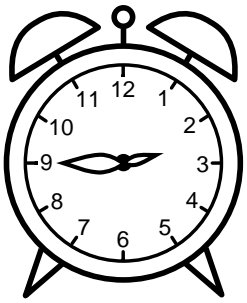

02:45

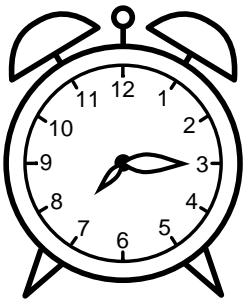

07:15

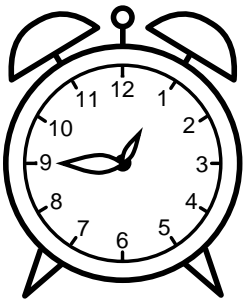

12:45

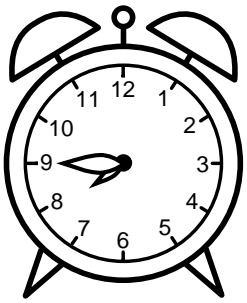

07:45

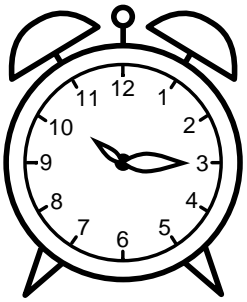

10:15

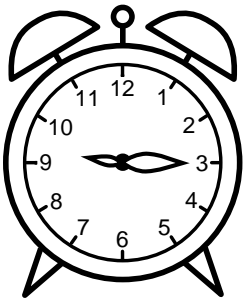

09:15

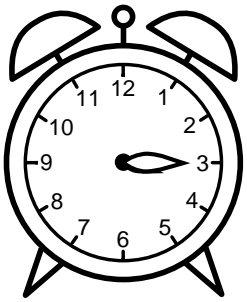

03:15