Hvad er klokken? Navn:_____ Klasse:_____

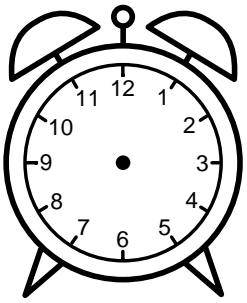

Se hvad klokken er under urene - tegn derefter de rigtige visere.

06:45

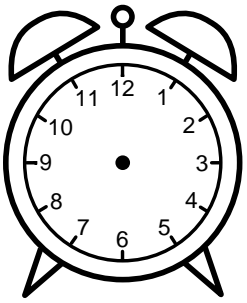

09:30

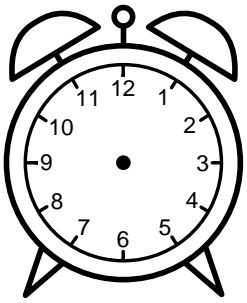

10:15

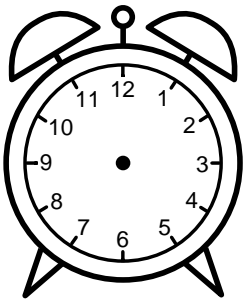

08:45

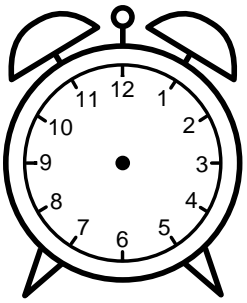

05:00

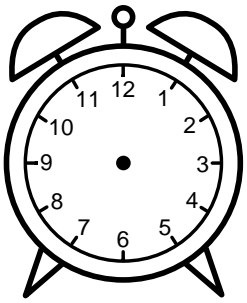

06:00

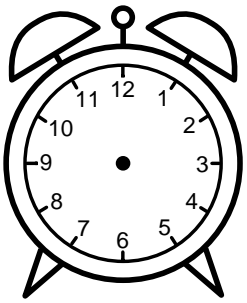

12:15

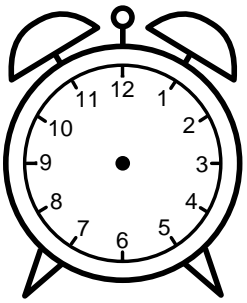

03:45

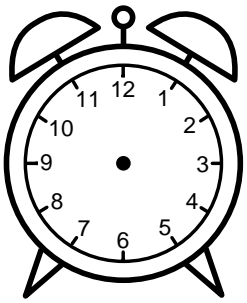

04:15

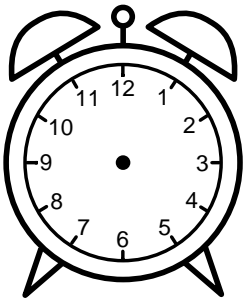

03:00

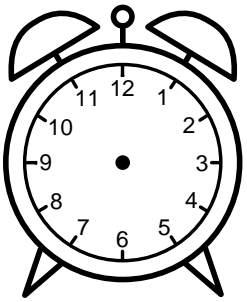

03:15

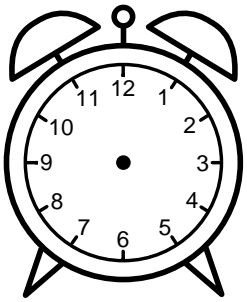

05:45

Hvad er klokken? Navn:_____ Klasse:_____

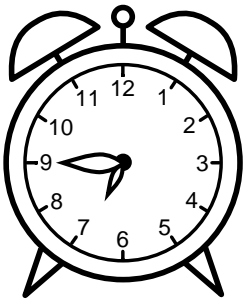

Se hvad klokken er under urene - tegn derefter de rigtige visere.

06:45

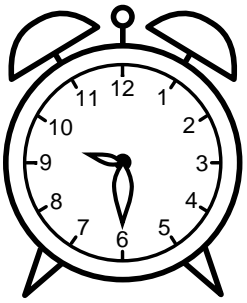

09:30

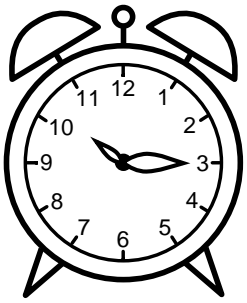

10:15

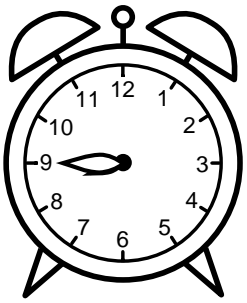

08:45

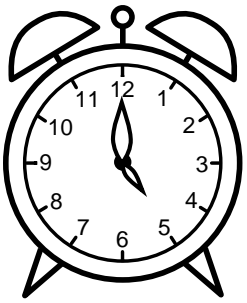

05:00

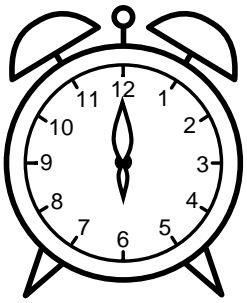

06:00

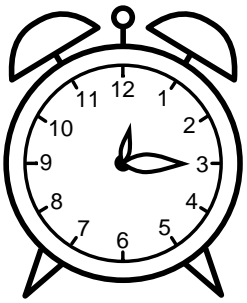

12:15

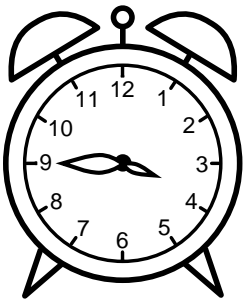

03:45

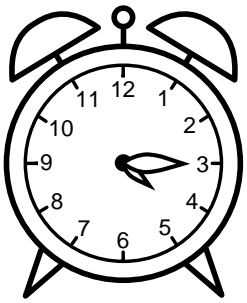

04:15

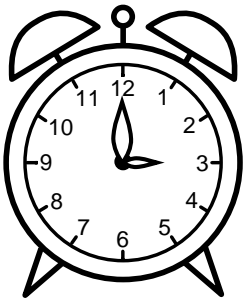

03:00

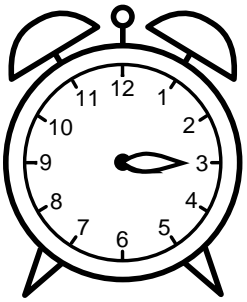

03:15

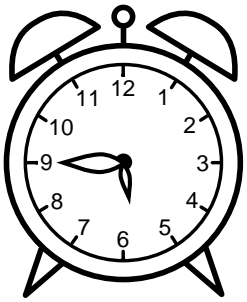

05:45