Hvad er klokken? Navn:_____ Klasse:_____

Se hvad klokken er under urene - tegn derefter de rigtige visere.

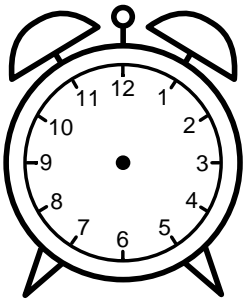

02:00

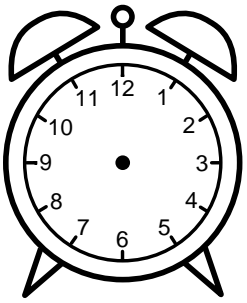

09:00

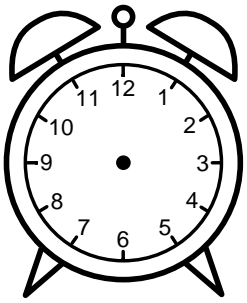

03:00

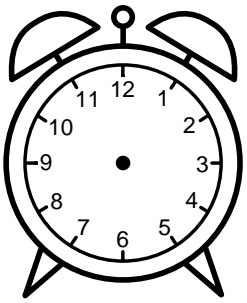

07:30

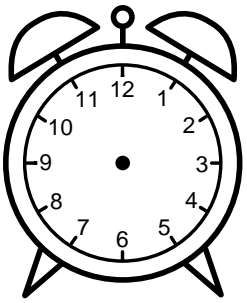

03:30

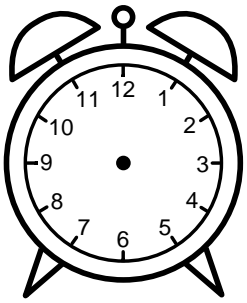

10:00

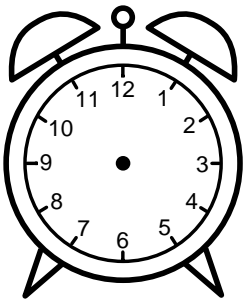

04:30

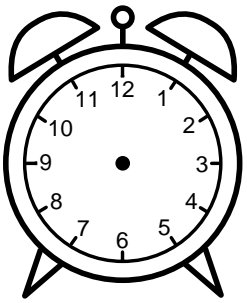

09:30

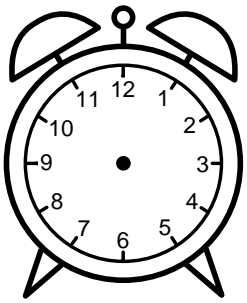

08:30

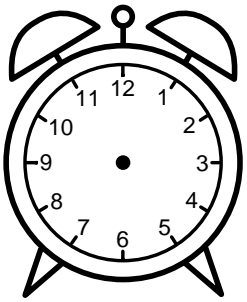

01:00

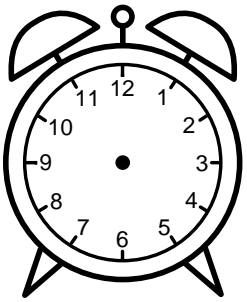

10:30

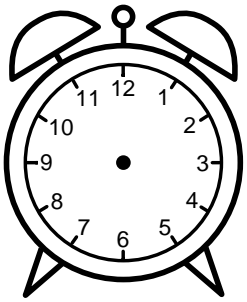

11:30

Hvad er klokken? Navn:_____ Klasse:_____

Se hvad klokken er under urene - tegn derefter de rigtige visere.

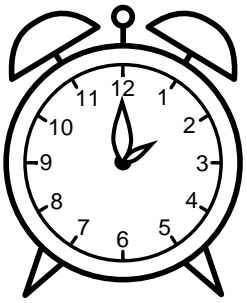

02:00

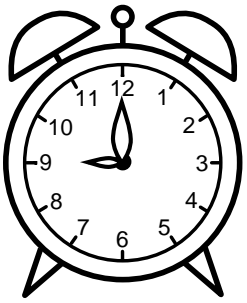

09:00

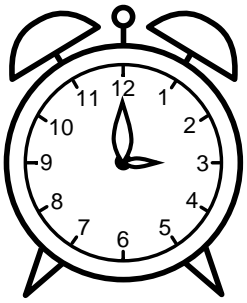

03:00

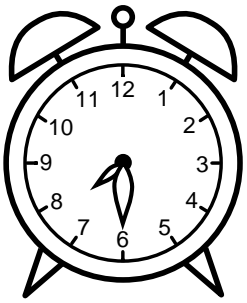

07:30

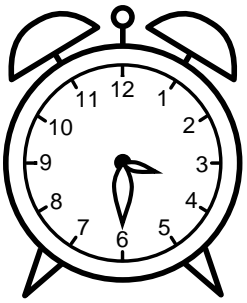

03:30

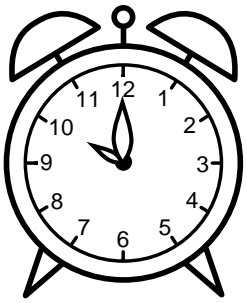

10:00

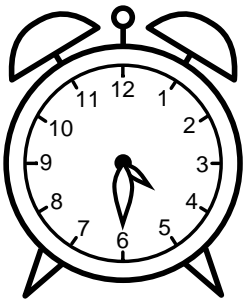

04:30

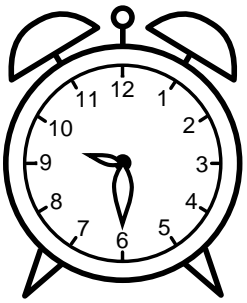

09:30

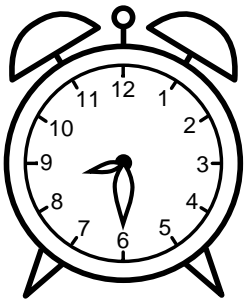

08:30

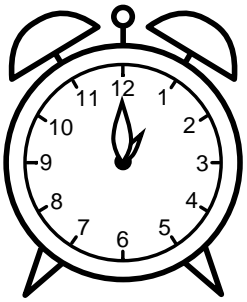

01:00

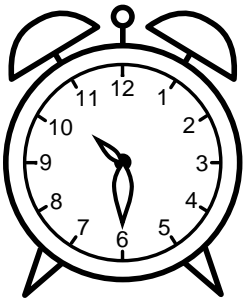

10:30

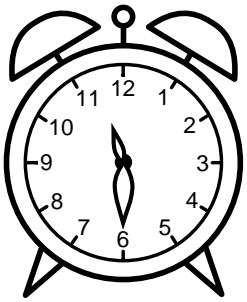

11:30