Hvad er klokken? Navn:_____ Klasse:_____

Se hvad klokken er under urene - tegn derefter de rigtige visere.

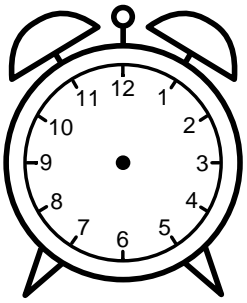

05:30

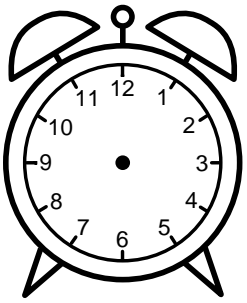

07:30

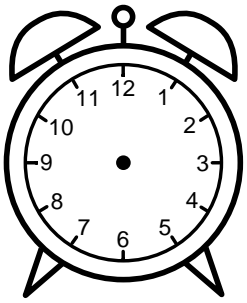

04:30

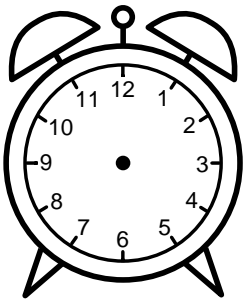

11:30

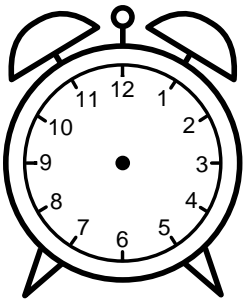

03:30

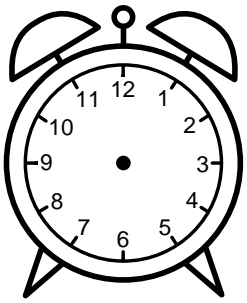

10:30

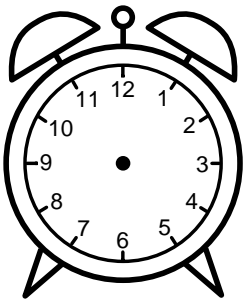

12:30

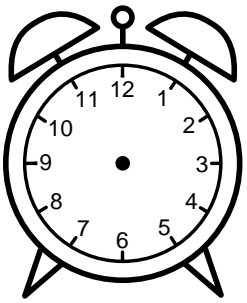

09:30

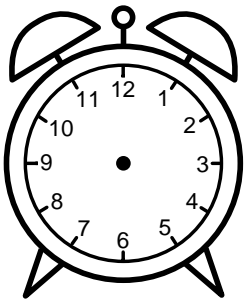

02:30

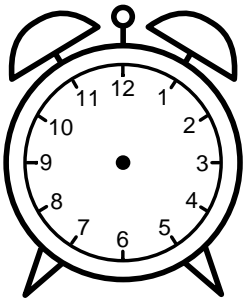

01:30

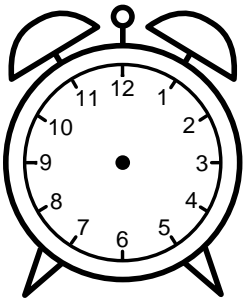

08:30

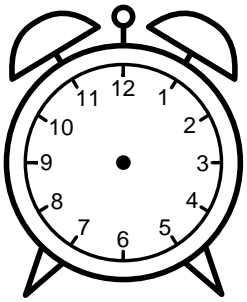

07:30

Hvad er klokken? Navn:_____ Klasse:_____

Se hvad klokken er under urene - tegn derefter de rigtige visere.

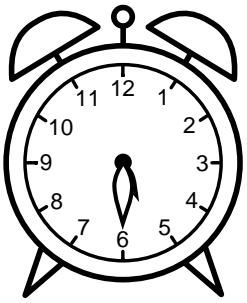

05:30

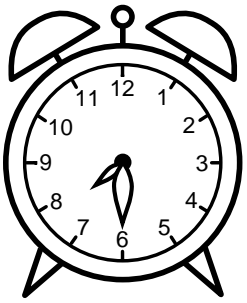

07:30

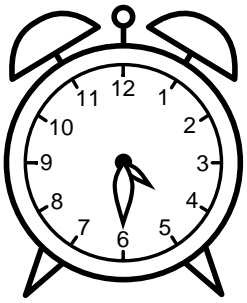

04:30

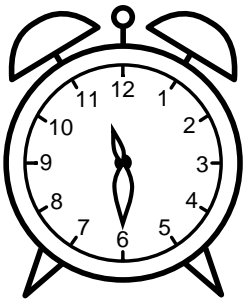

11:30

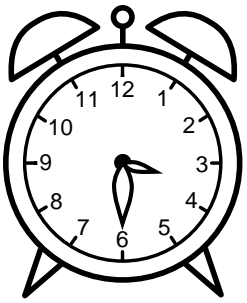

03:30

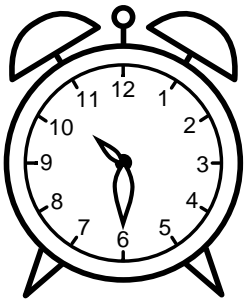

10:30

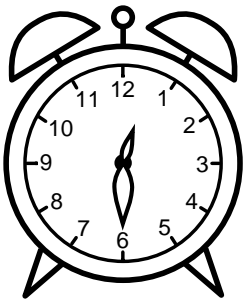

12:30

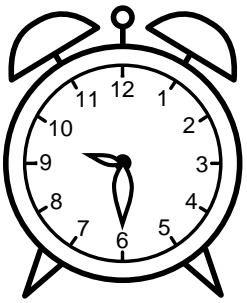

09:30

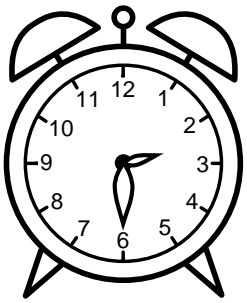

02:30

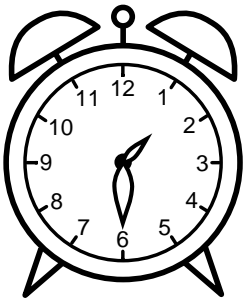

01:30

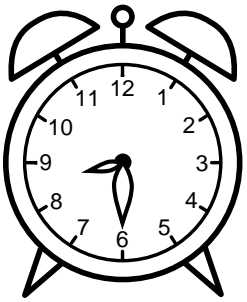

08:30

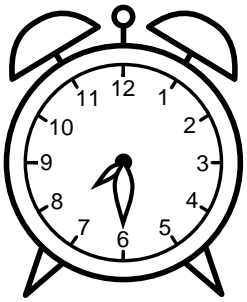

07:30