Hvad er klokken? Navn:_____ Klasse:_____

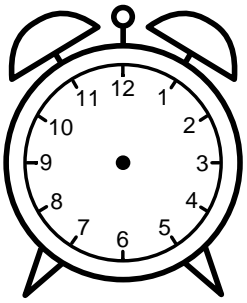

Se hvad klokken er under urene - tegn derefter de rigtige visere.

03:30

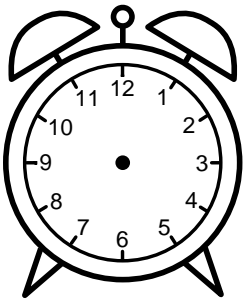

01:00

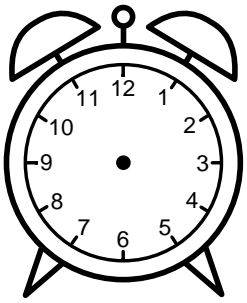

07:30

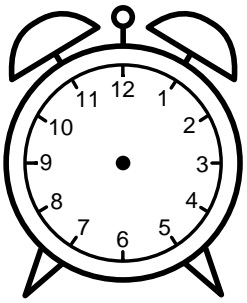

02:00

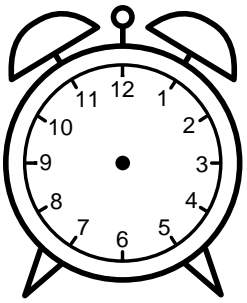

04:15

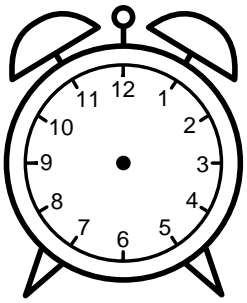

03:00

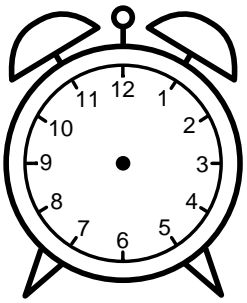

06:45

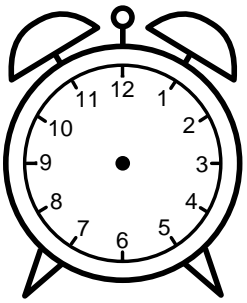

08:15

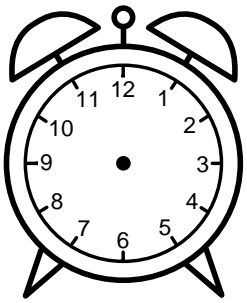

12:45

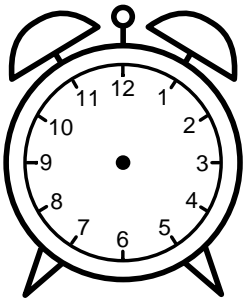

05:45

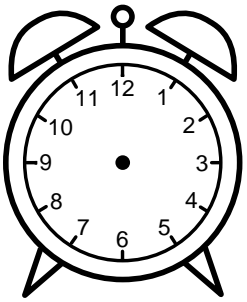

12:15

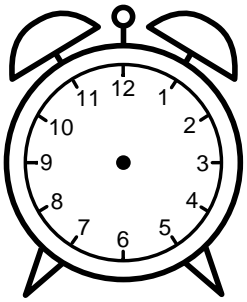

12:30

Hvad er klokken? Navn:_____ Klasse:_____

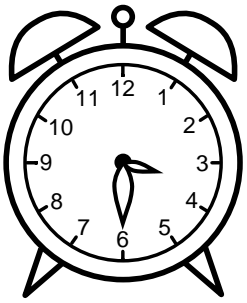

Se hvad klokken er under urene - tegn derefter de rigtige visere.

03:30

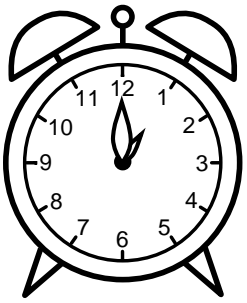

01:00

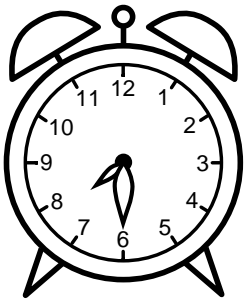

07:30

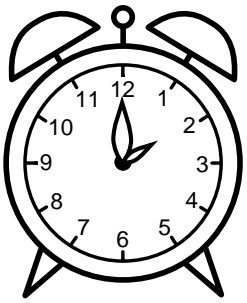

02:00

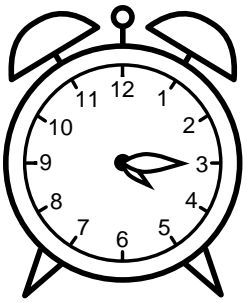

04:15

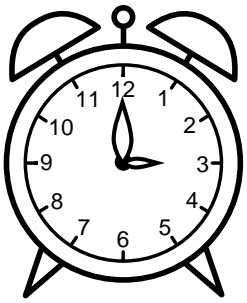

03:00

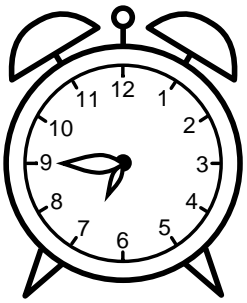

06:45

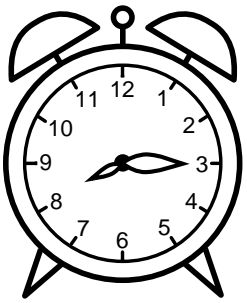

08:15

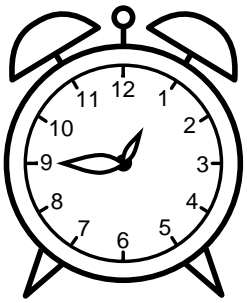

12:45

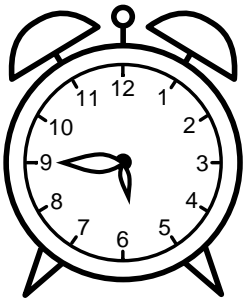

05:45

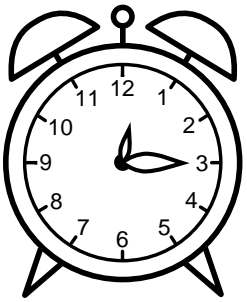

12:15

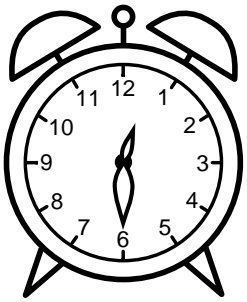

12:30