Hvad er klokken? Navn:_____ Klasse:_____

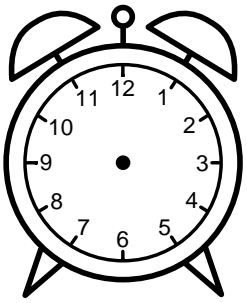

Se hvad klokken er under urene - tegn derefter de rigtige visere.

03:15

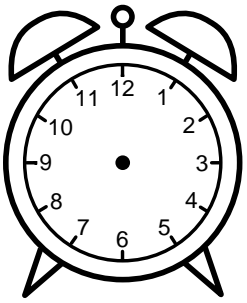

12:45

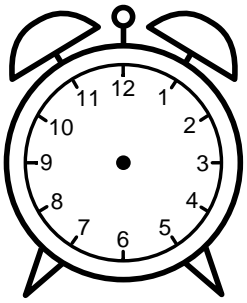

06:15

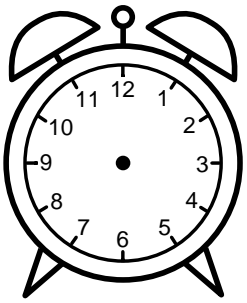

09:45

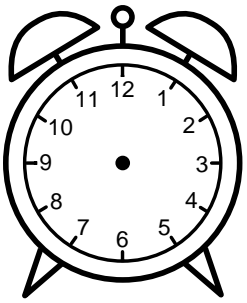

07:45

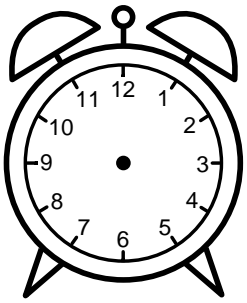

08:15

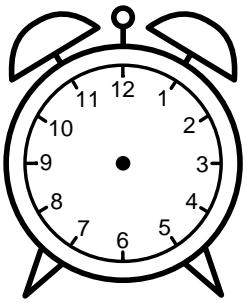

08:45

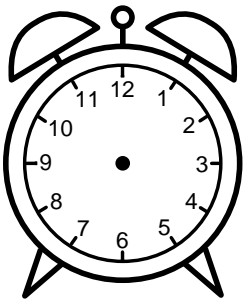

07:15

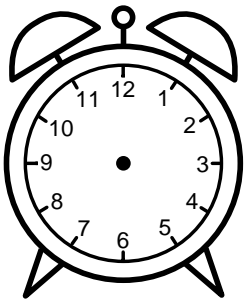

12:15

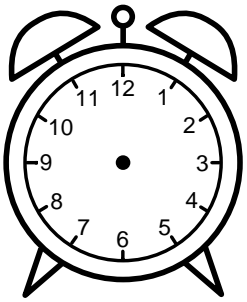

02:45

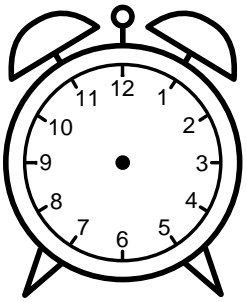

03:45

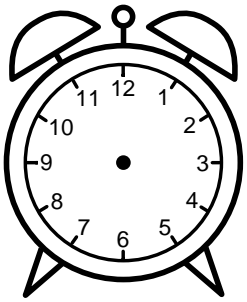

05:15

Hvad er klokken? Navn:_____ Klasse:_____

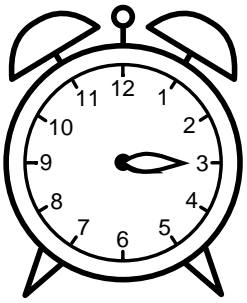

Se hvad klokken er under urene - tegn derefter de rigtige visere.

03:15

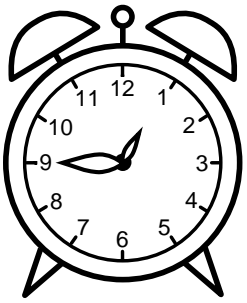

12:45

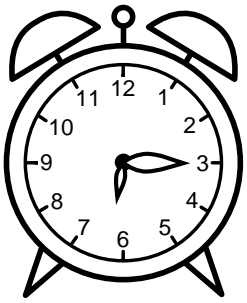

06:15

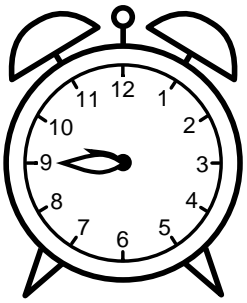

09:45

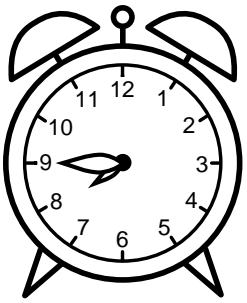

07:45

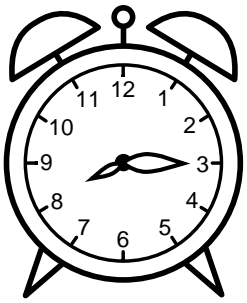

08:15

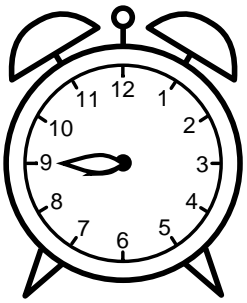

08:45

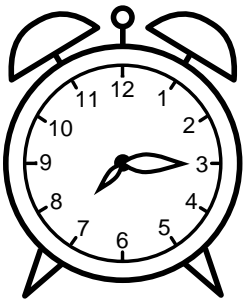

07:15

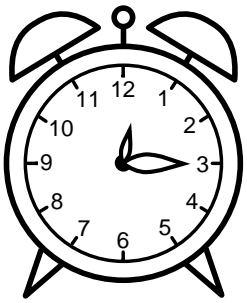

12:15

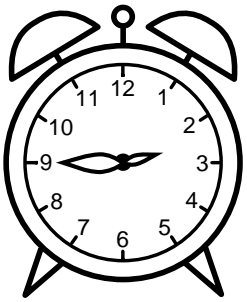

02:45

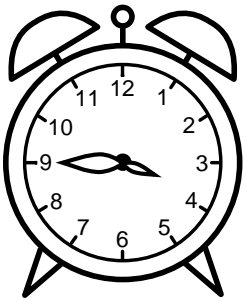

03:45

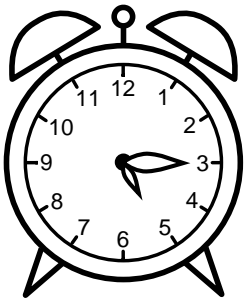

05:15