Hvad er klokken? Navn:_____ Klasse:_____

Se hvad klokken er under urene - tegn derefter de rigtige visere.

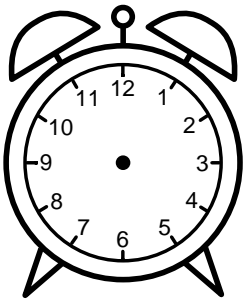

08:00

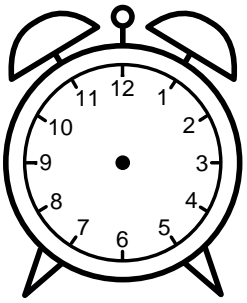

01:00

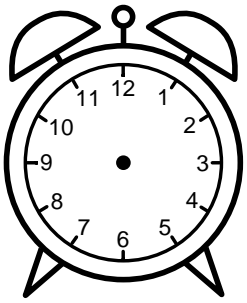

02:30

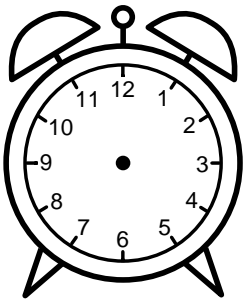

08:30

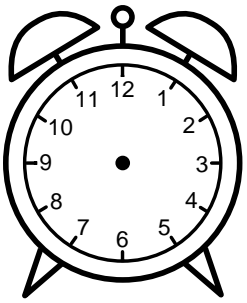

06:00

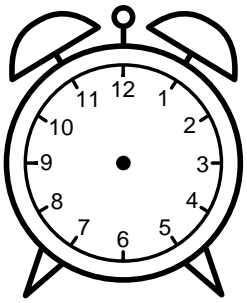

05:00

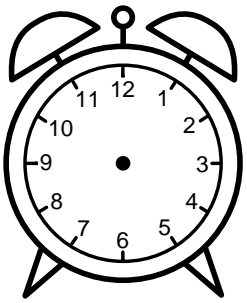

09:30

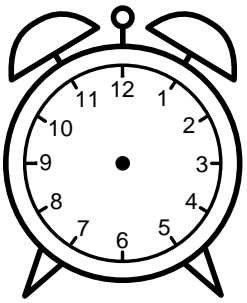

11:00

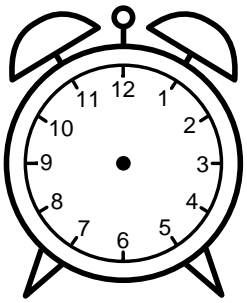

05:30

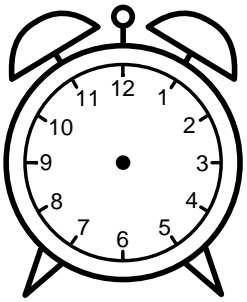

10:30

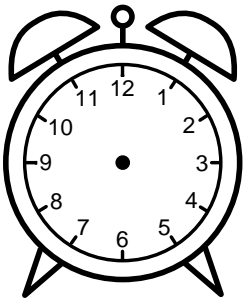

12:30

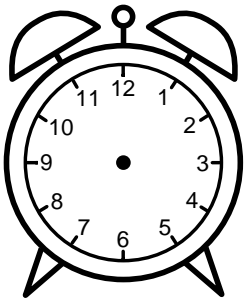

04:30

Hvad er klokken? Navn:_____ Klasse:_____

Se hvad klokken er under urene - tegn derefter de rigtige visere.

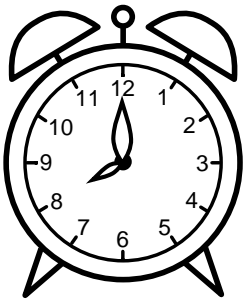

08:00

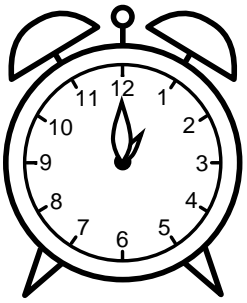

01:00

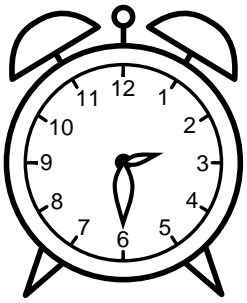

02:30

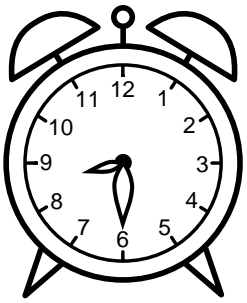

08:30

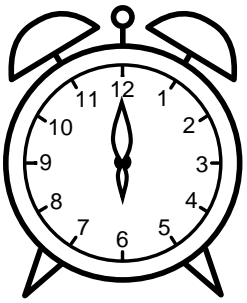

06:00

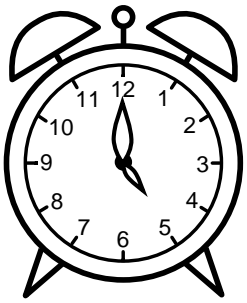

05:00

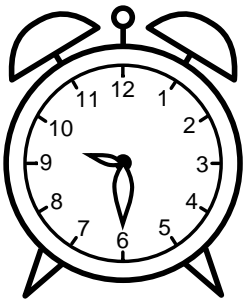

09:30

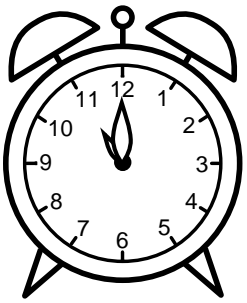

11:00

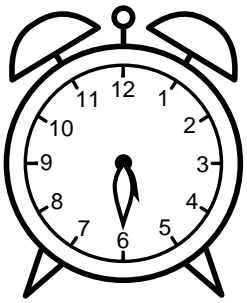

05:30

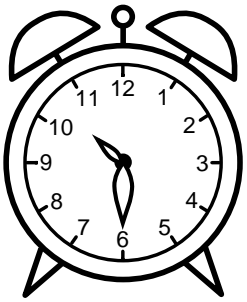

10:30

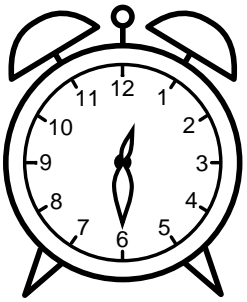

12:30

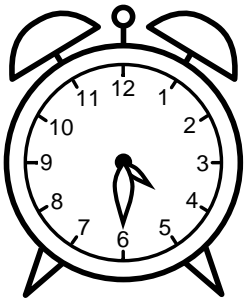

04:30