Hvad er klokken? Navn:_____ Klasse:_____

Se hvad klokken er under urene - tegn derefter de rigtige visere.

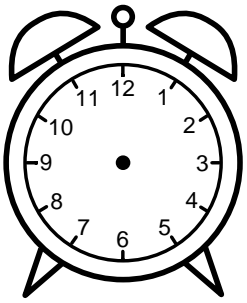

06:00

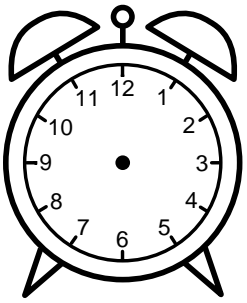

04:15

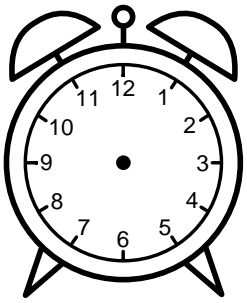

10:45

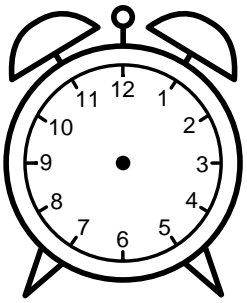

06:15

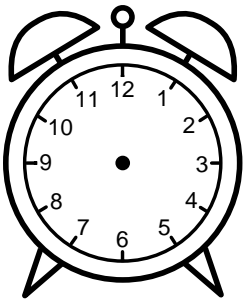

01:45

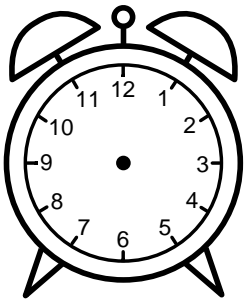

10:30

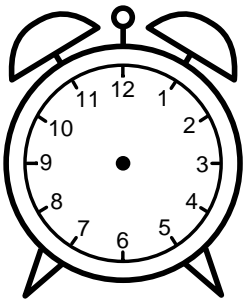

04:30

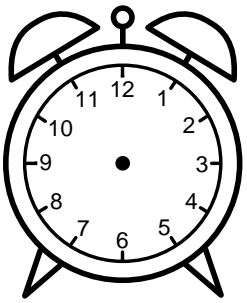

05:00

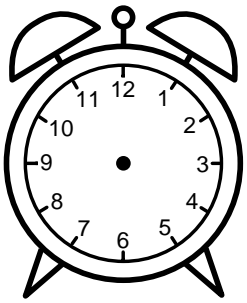

09:45

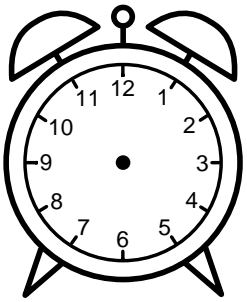

09:15

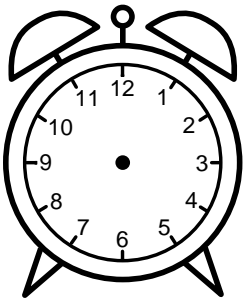

11:45

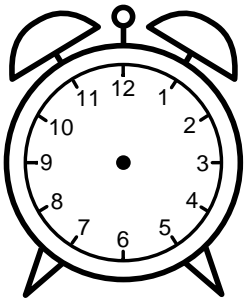

11:15

Hvad er klokken? Navn:_____ Klasse:_____

Se hvad klokken er under urene - tegn derefter de rigtige visere.

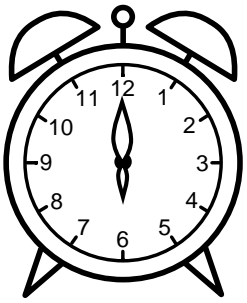

06:00

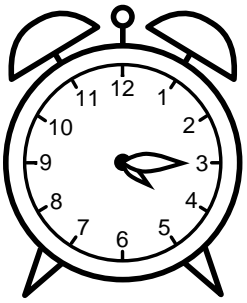

04:15

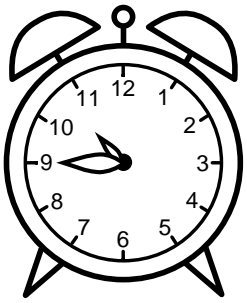

10:45

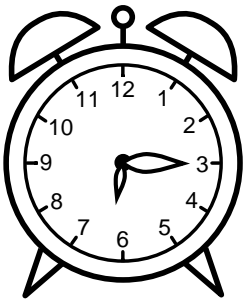

06:15

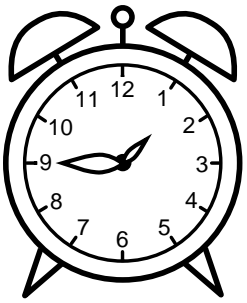

01:45

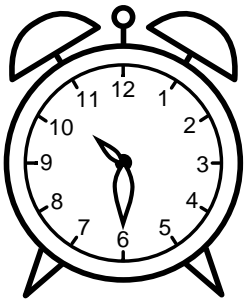

10:30

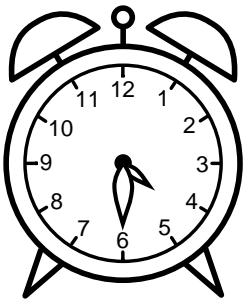

04:30

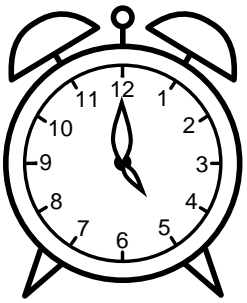

05:00

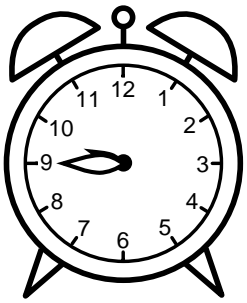

09:45

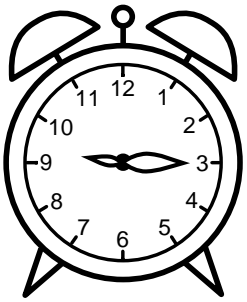

09:15

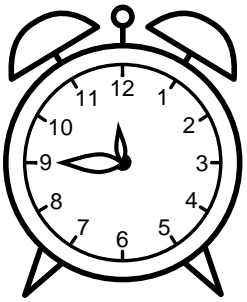

11:45

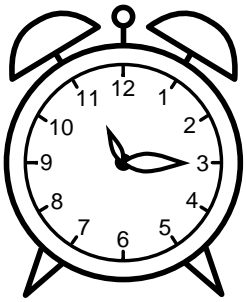

11:15