Hvad er klokken? Navn:_____ Klasse:_____

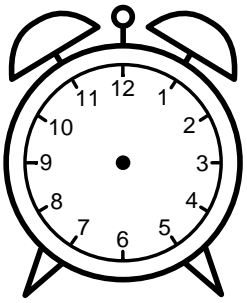

Se hvad klokken er under urene - tegn derefter de rigtige visere.

11:15

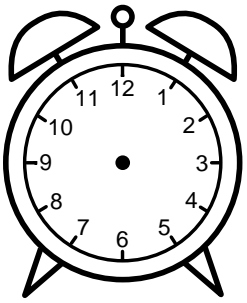

10:45

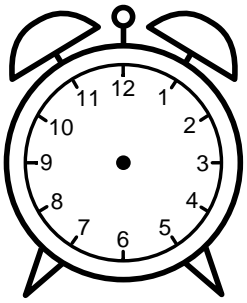

12:45

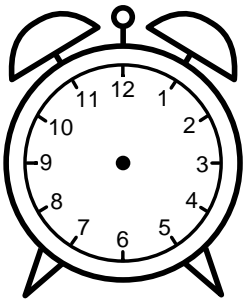

11:45

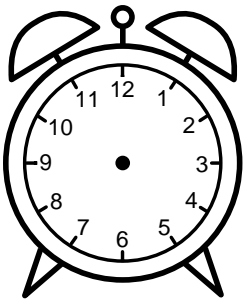

08:15

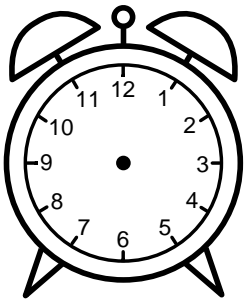

02:45

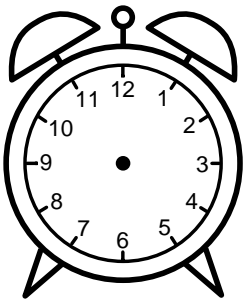

04:15

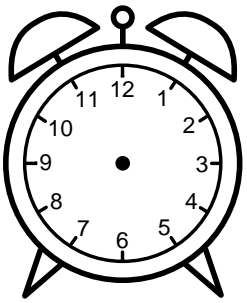

01:45

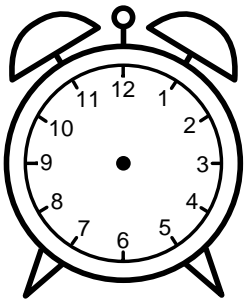

06:45

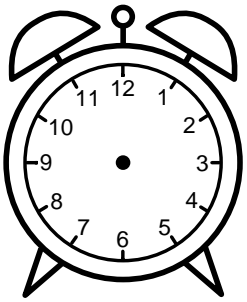

03:45

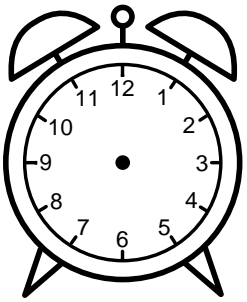

09:15

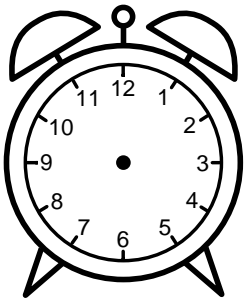

10:15

Hvad er klokken? Navn:_____ Klasse:_____

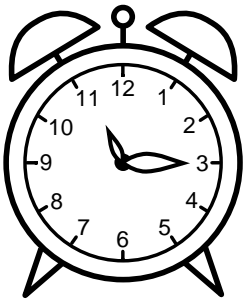

Se hvad klokken er under urene - tegn derefter de rigtige visere.

11:15

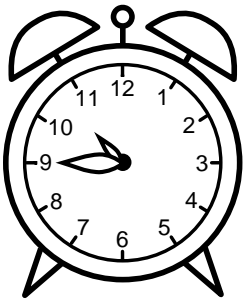

10:45

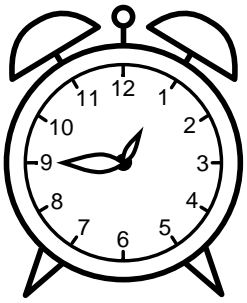

12:45

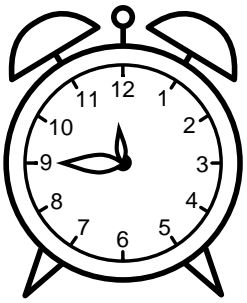

11:45

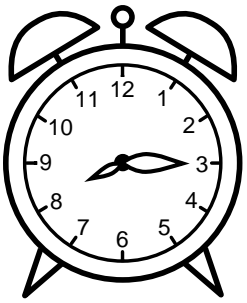

08:15

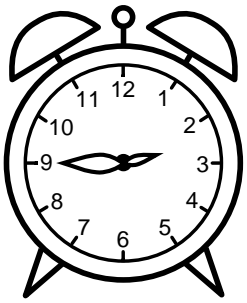

02:45

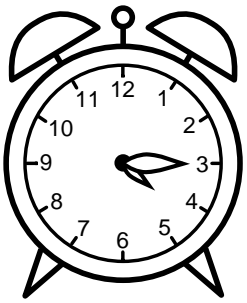

04:15

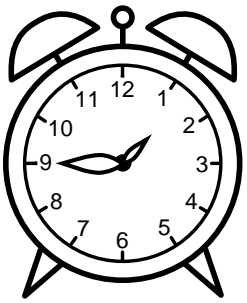

01:45

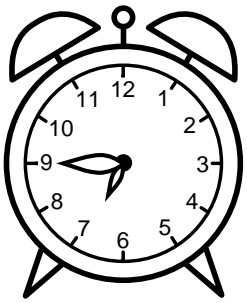

06:45

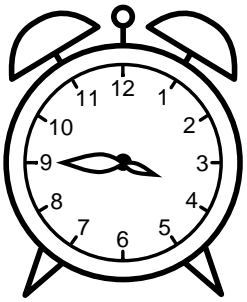

03:45

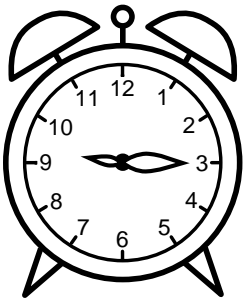

09:15

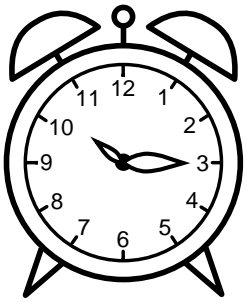

10:15