Hvad er klokken? Navn:_____ Klasse:_____

Se hvad klokken er under urene - tegn derefter de rigtige visere.

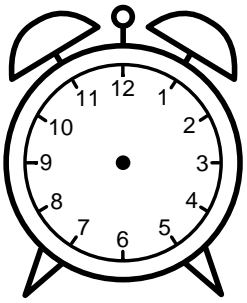

12:30

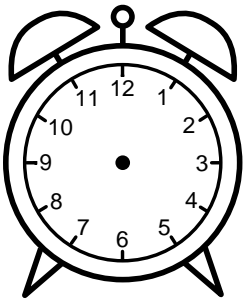

07:30

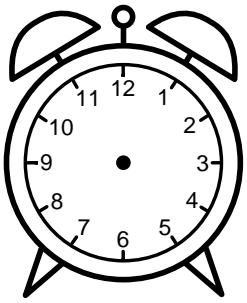

02:30

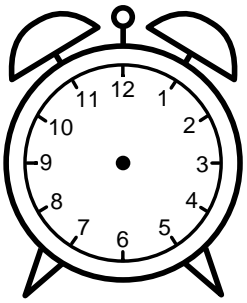

05:30

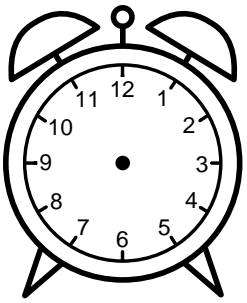

09:30

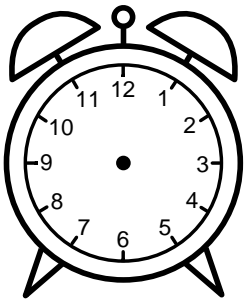

01:30

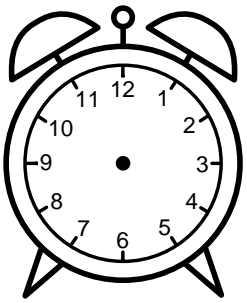

11:30

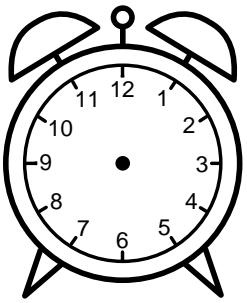

03:30

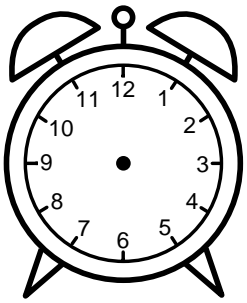

04:30

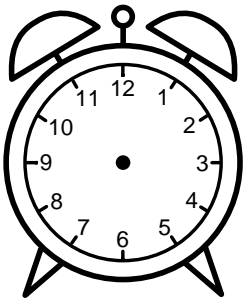

08:30

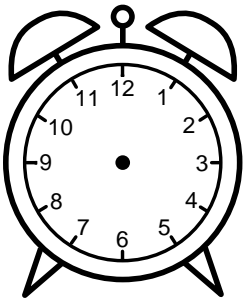

07:30

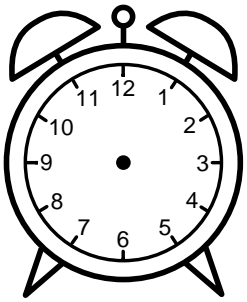

10:30

Hvad er klokken? Navn:_____ Klasse:_____

Se hvad klokken er under urene - tegn derefter de rigtige visere.

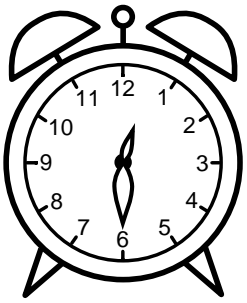

12:30

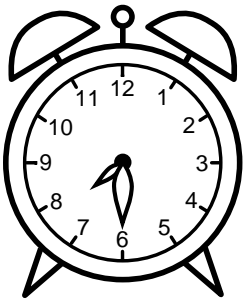

07:30

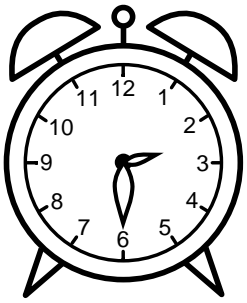

02:30

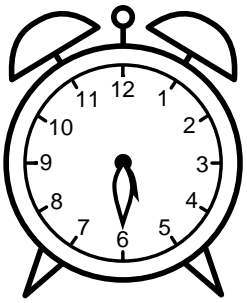

05:30

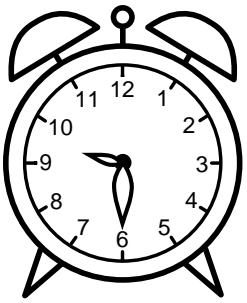

09:30

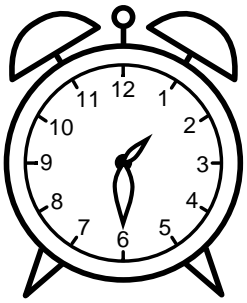

01:30

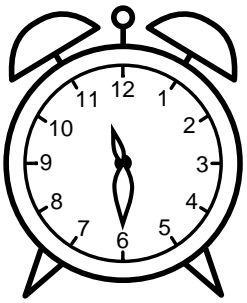

11:30

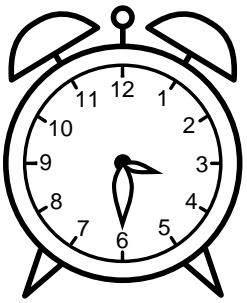

03:30

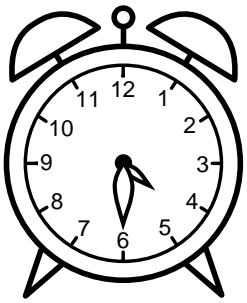

04:30

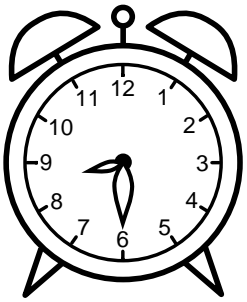

08:30

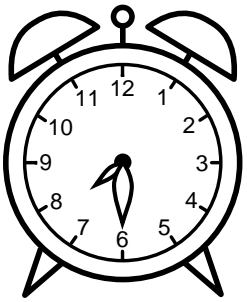

07:30

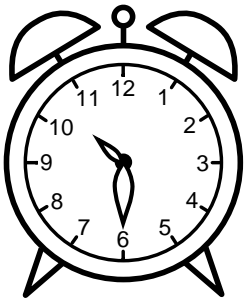

10:30