Hvad er klokken? Navn:_____ Klasse:_____

Se hvad klokken er under urene - tegn derefter de rigtige visere.

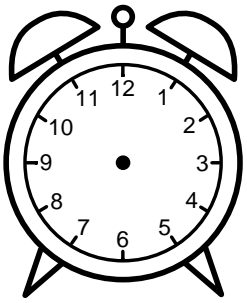

04:00

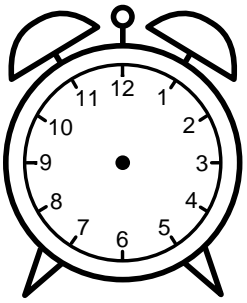

10:00

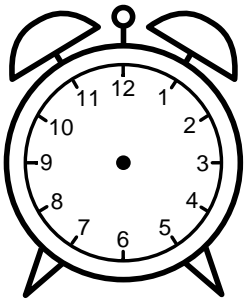

11:30

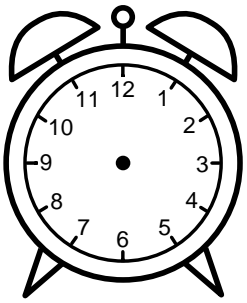

07:30

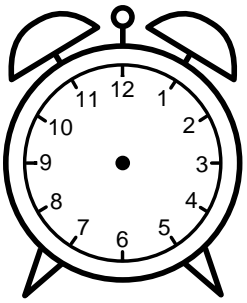

03:00

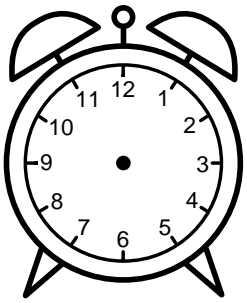

05:00

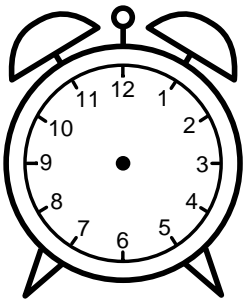

11:00

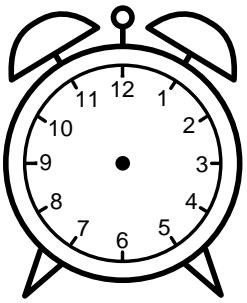

12:00

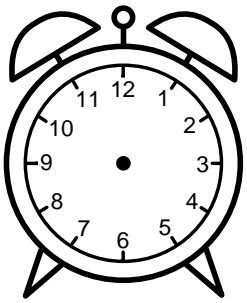

01:00

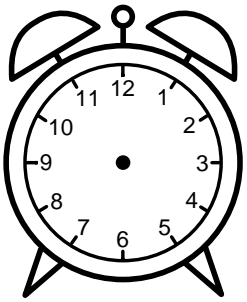

07:30

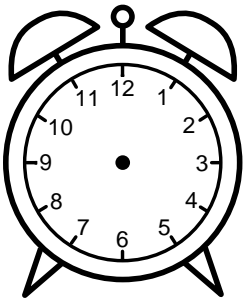

07:00

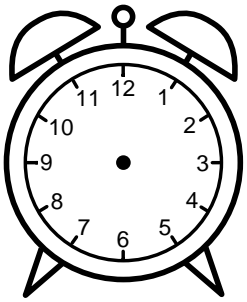

02:00

Hvad er klokken? Navn:_____ Klasse:_____

Se hvad klokken er under urene - tegn derefter de rigtige visere.

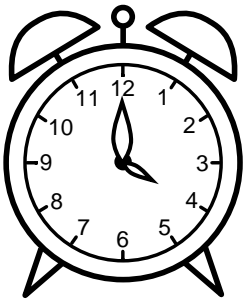

04:00

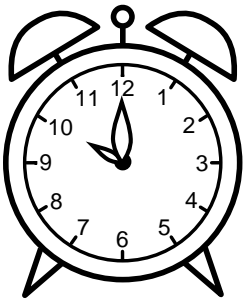

10:00

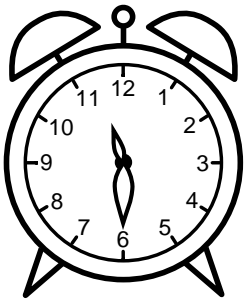

11:30

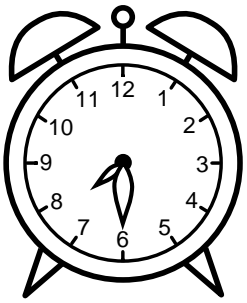

07:30

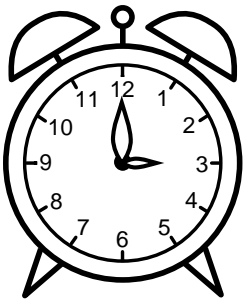

03:00

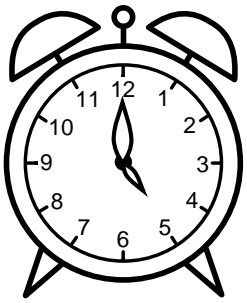

05:00

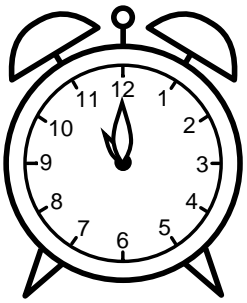

11:00

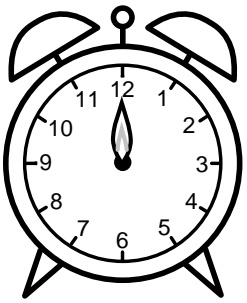

12:00

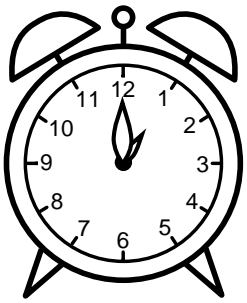

01:00

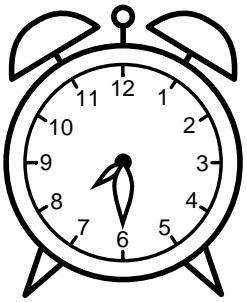

07:30

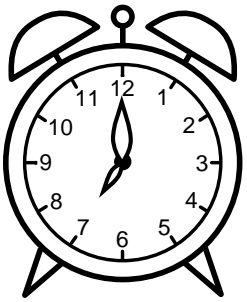

07:00

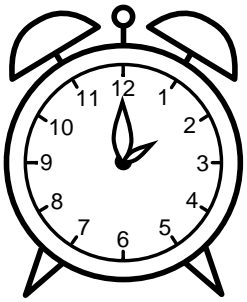

02:00