Hvad er klokken? Navn:_____ Klasse:_____

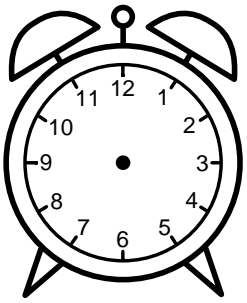

Se hvad klokken er under urene - tegn derefter de rigtige visere.

08:00

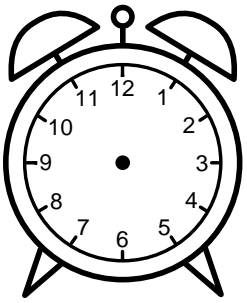

10:00

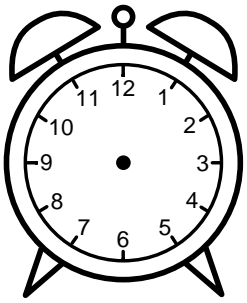

03:00

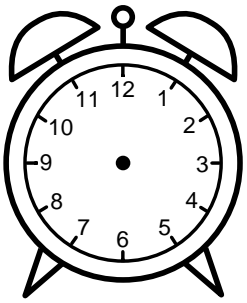

08:15

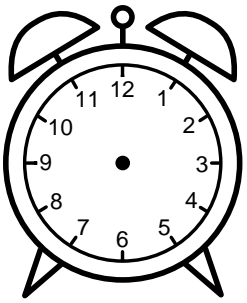

11:30

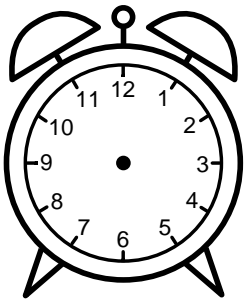

03:15

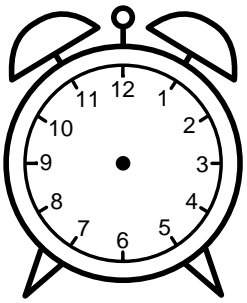

03:30

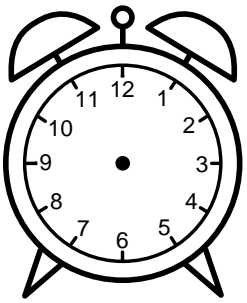

02:30

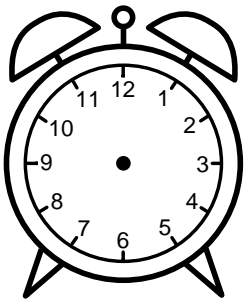

05:00

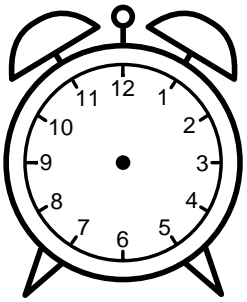

06:45

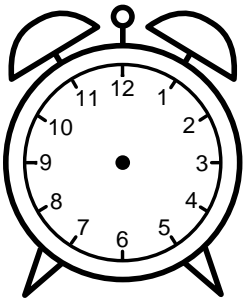

09:45

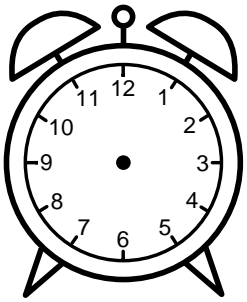

04:45

Hvad er klokken? Navn:_____ Klasse:_____

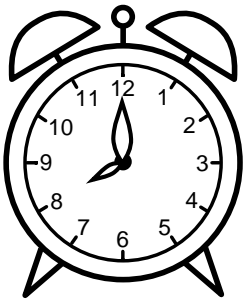

Se hvad klokken er under urene - tegn derefter de rigtige visere.

08:00

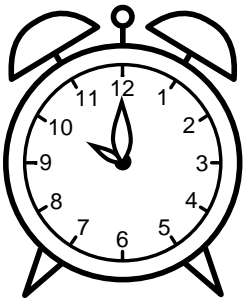

10:00

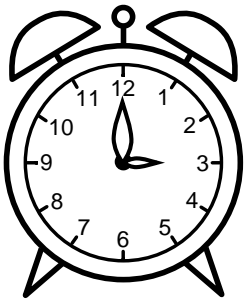

03:00

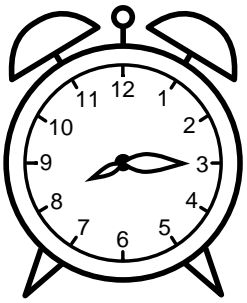

08:15

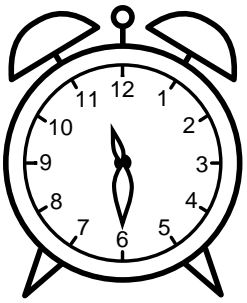

11:30

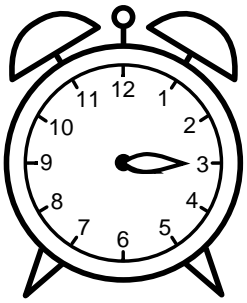

03:15

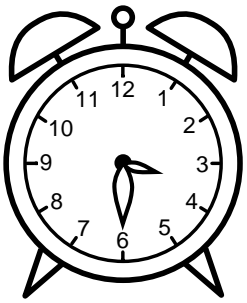

03:30

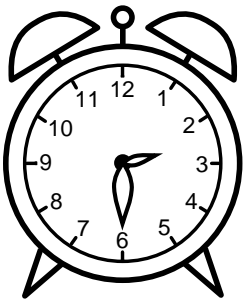

02:30

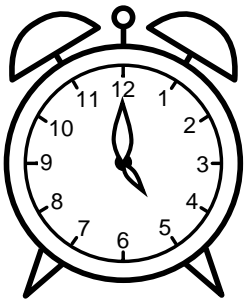

05:00

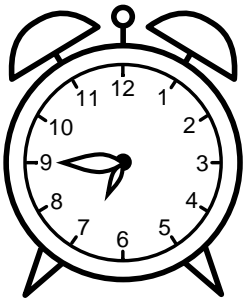

06:45

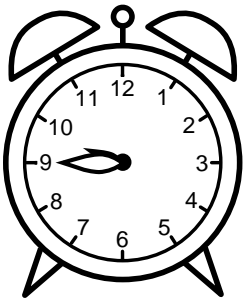

09:45

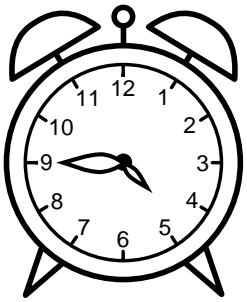

04:45