Hvad er klokken? Navn:_____ Klasse:_____

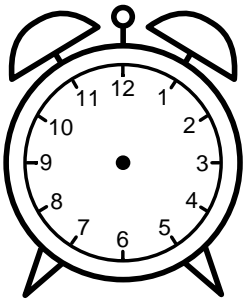

Se hvad klokken er under urene - tegn derefter de rigtige visere.

10:30

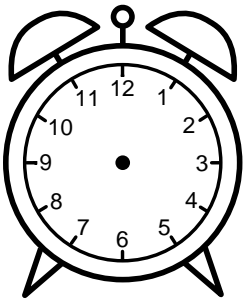

05:30

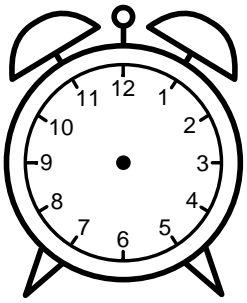

09:30

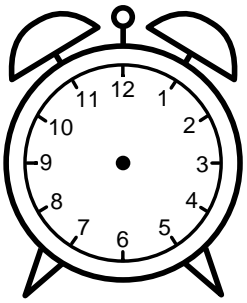

08:30

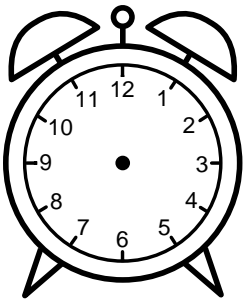

02:30

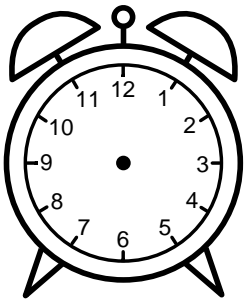

01:30

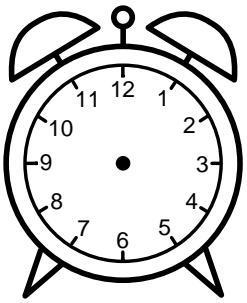

11:30

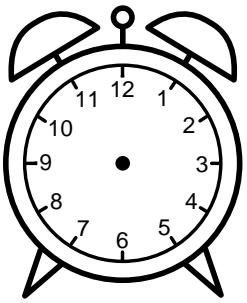

03:30

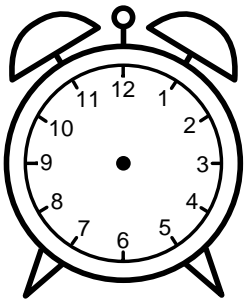

07:30

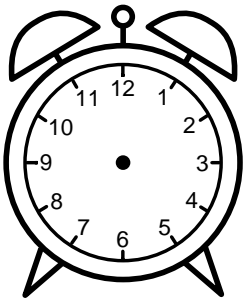

04:30

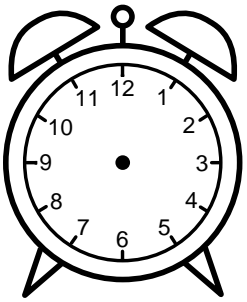

07:30

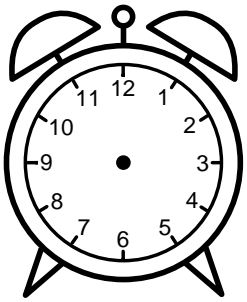

12:30

Hvad er klokken? Navn:_____ Klasse:_____

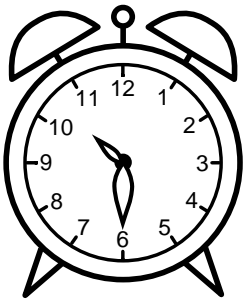

Se hvad klokken er under urene - tegn derefter de rigtige visere.

10:30

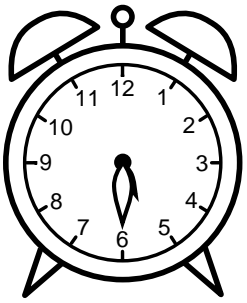

05:30

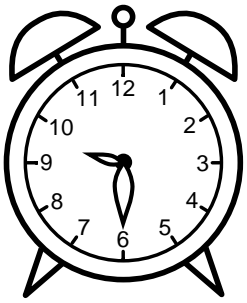

09:30

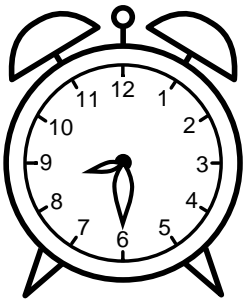

08:30

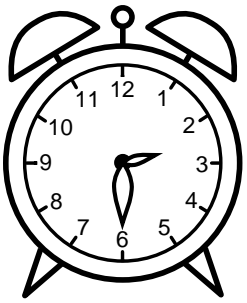

02:30

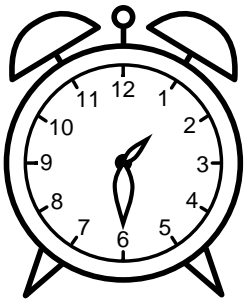

01:30

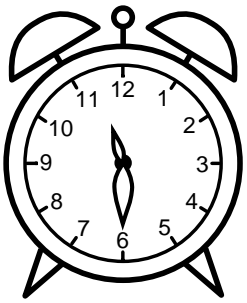

11:30

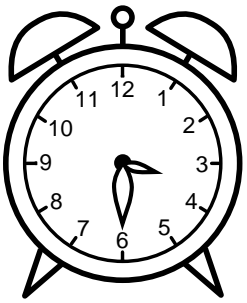

03:30

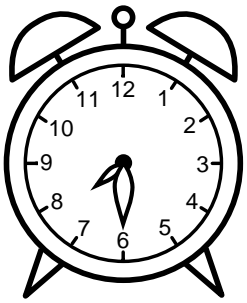

07:30

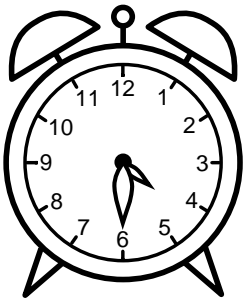

04:30

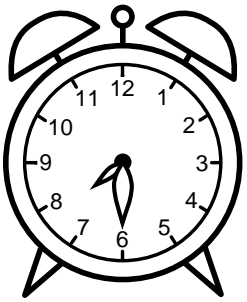

07:30

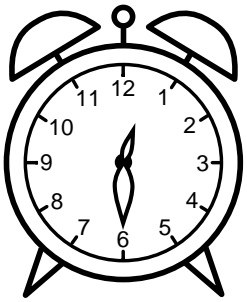

12:30