Hvad er klokken? Navn:_____ Klasse:_____

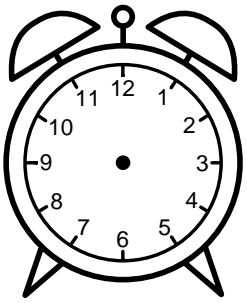

Se hvad klokken er under urene - tegn derefter de rigtige visere.

03:00

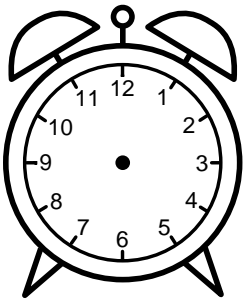

02:00

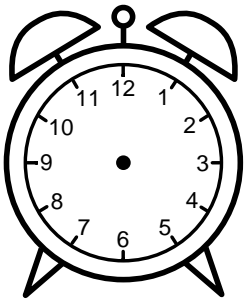

08:00

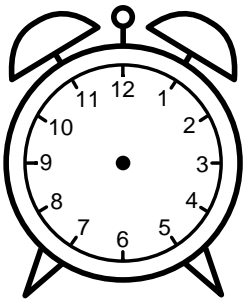

10:00

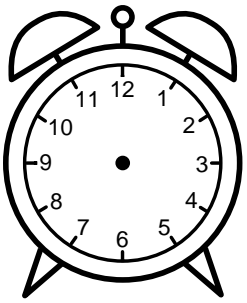

01:00

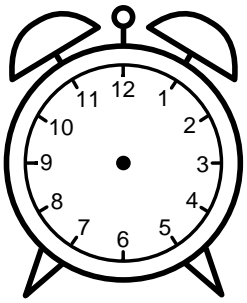

11:00

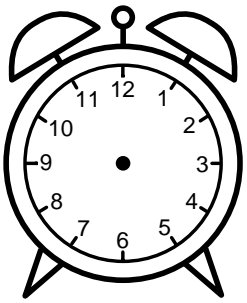

06:00

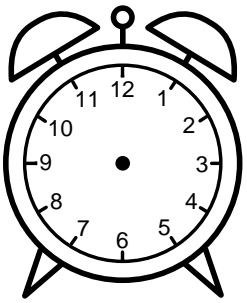

05:00

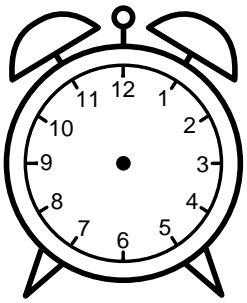

12:00

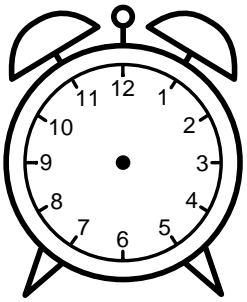

04:00

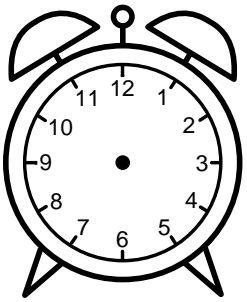

07:00

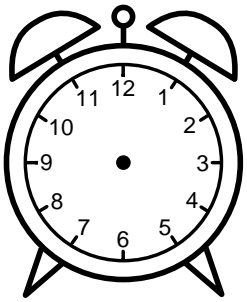

09:00

Hvad er klokken? Navn:_____ Klasse:_____

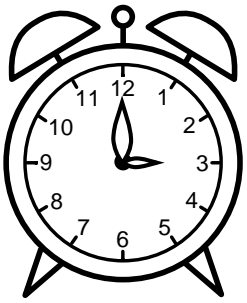

Se hvad klokken er under urene - tegn derefter de rigtige visere.

03:00

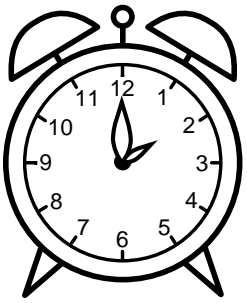

02:00

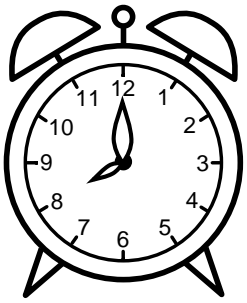

08:00

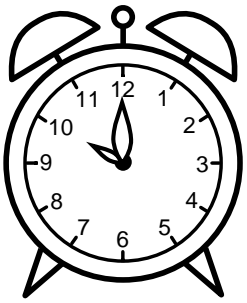

10:00

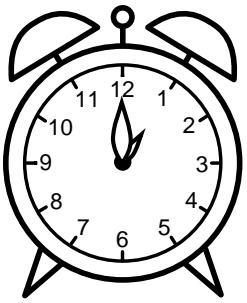

01:00

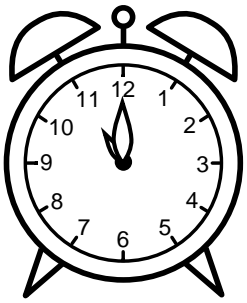

11:00

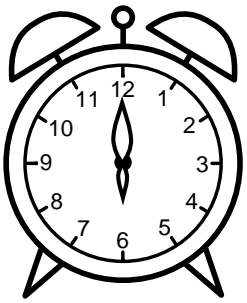

06:00

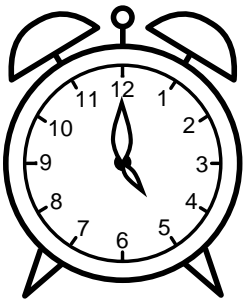

05:00

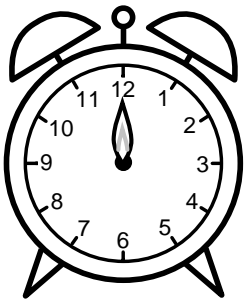

12:00

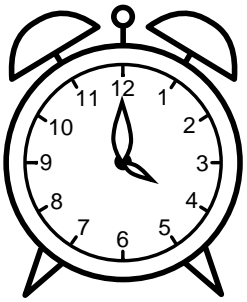

04:00

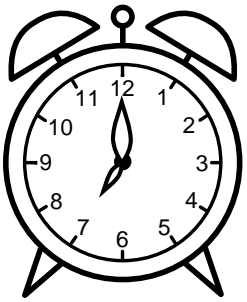

07:00

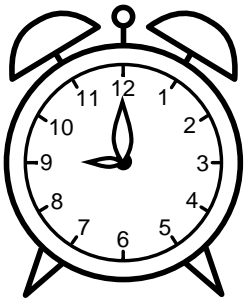

09:00