Hvad er klokken? Navn:_____ Klasse:_____

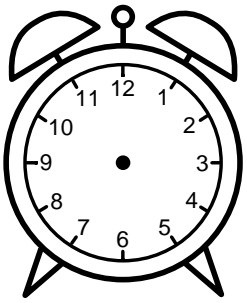

Se hvad klokken er under urene - tegn derefter de rigtige visere.

11:45

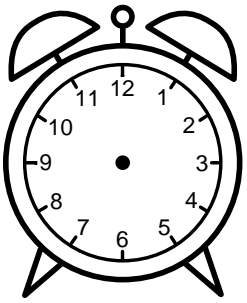

07:15

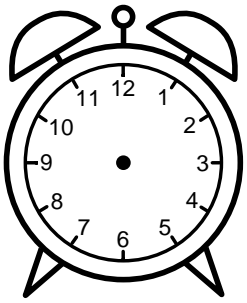

01:45

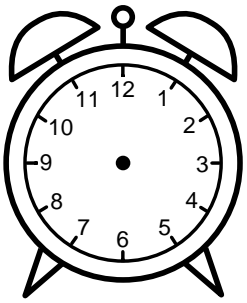

08:15

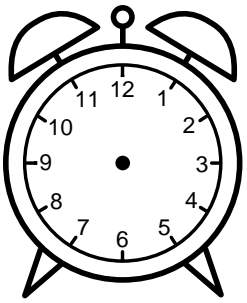

03:45

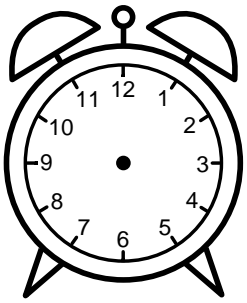

10:15

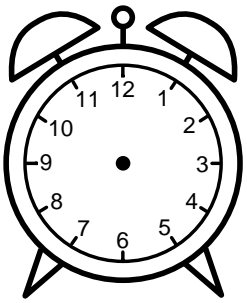

07:45

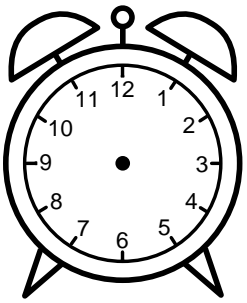

09:15

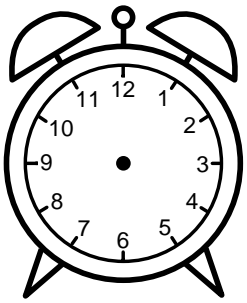

06:45

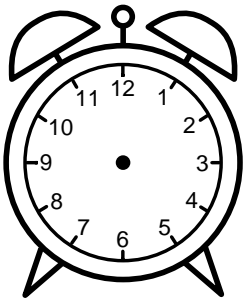

02:15

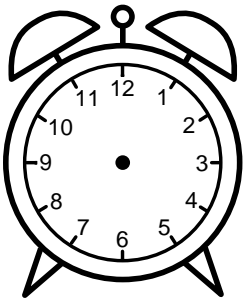

04:45

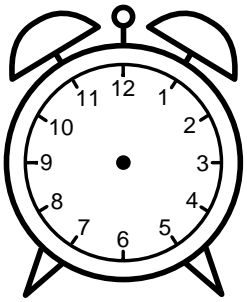

12:45

Hvad er klokken? Navn:_____ Klasse:_____

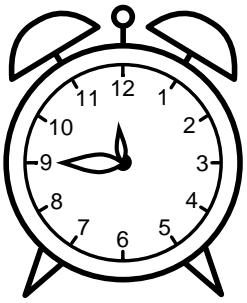

Se hvad klokken er under urene - tegn derefter de rigtige visere.

11:45

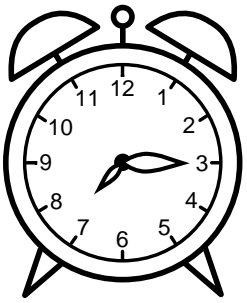

07:15

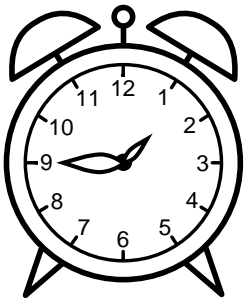

01:45

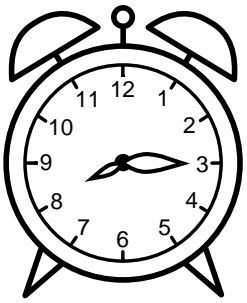

08:15

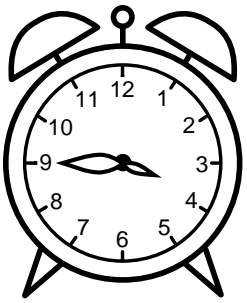

03:45

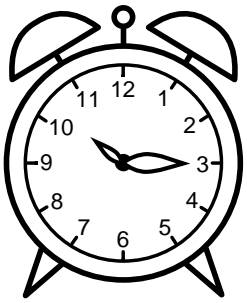

10:15

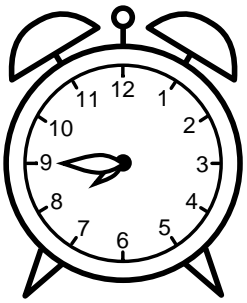

07:45

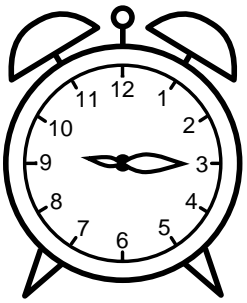

09:15

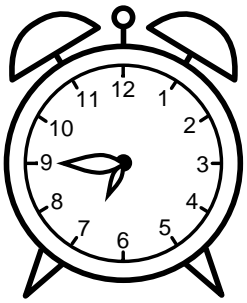

06:45

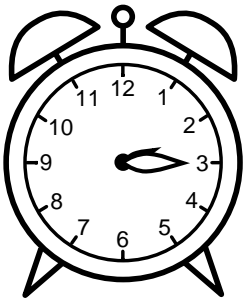

02:15

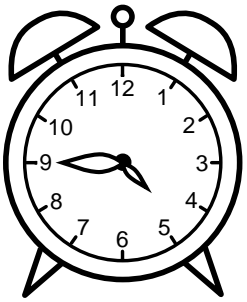

04:45

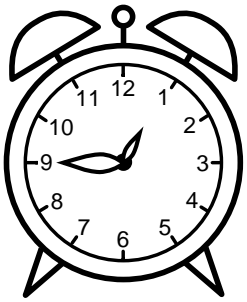

12:45