Hvad er klokken? Navn:_____ Klasse:_____

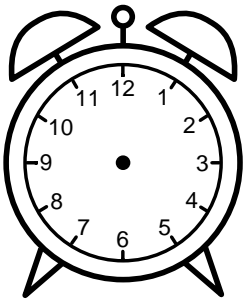

Se hvad klokken er under urene - tegn derefter de rigtige visere.

09:45

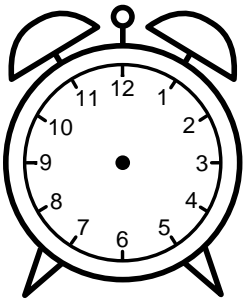

04:45

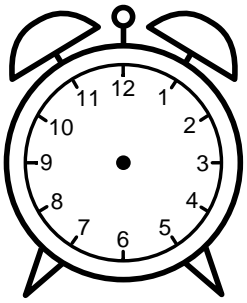

11:45

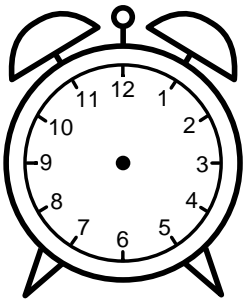

05:15

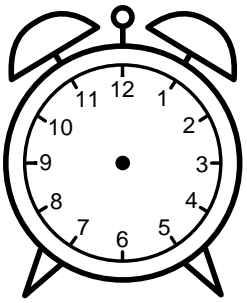

09:15

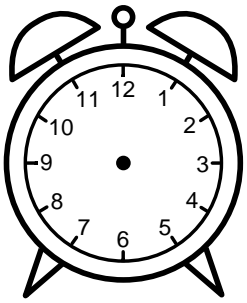

05:45

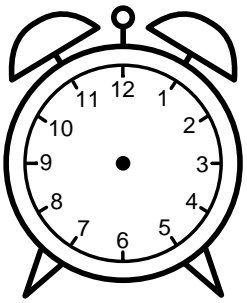

02:15

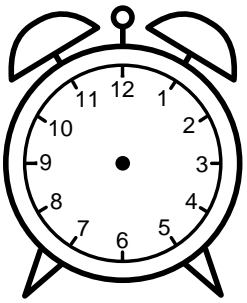

02:45

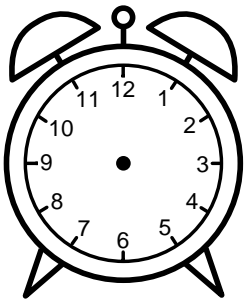

10:15

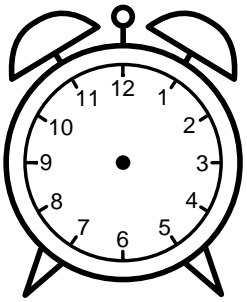

07:45

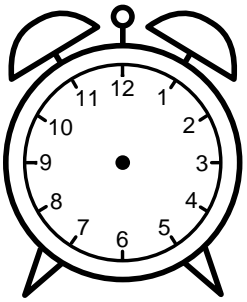

03:45

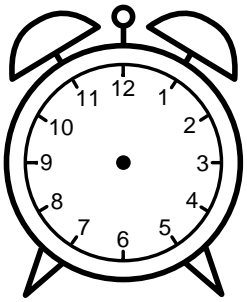

06:45

Hvad er klokken? Navn:_____ Klasse:_____

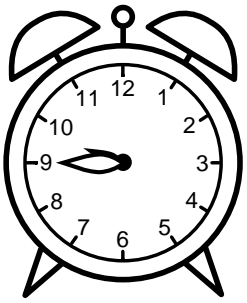

Se hvad klokken er under urene - tegn derefter de rigtige visere.

09:45

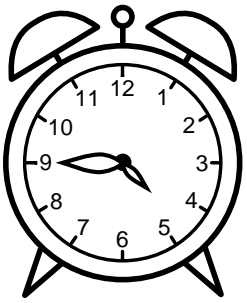

04:45

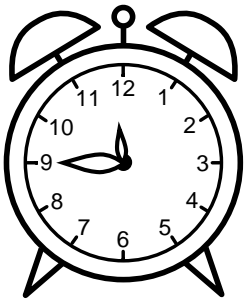

11:45

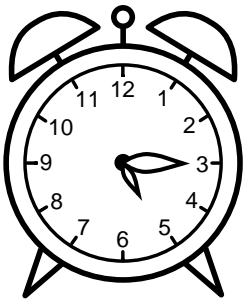

05:15

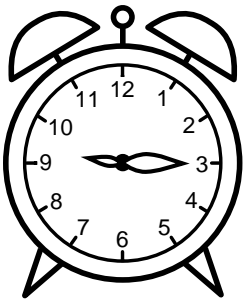

09:15

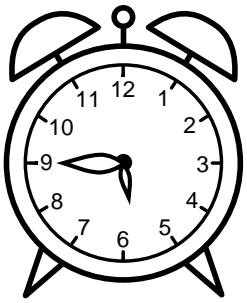

05:45

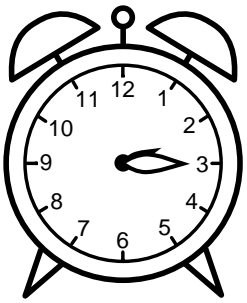

02:15

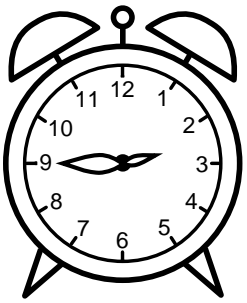

02:45

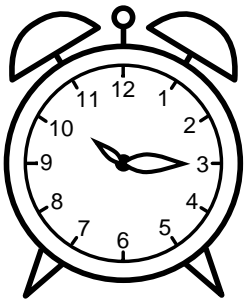

10:15

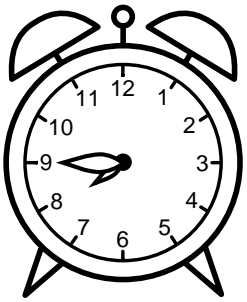

07:45

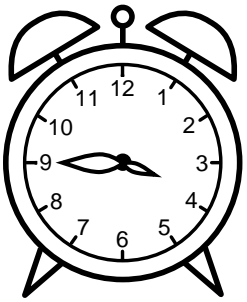

03:45

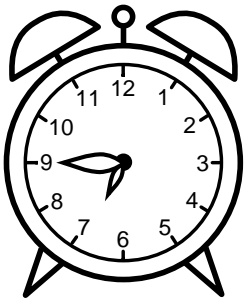

06:45