Hvad er klokken? Navn:_____ Klasse:_____

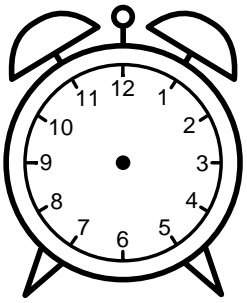

Se hvad klokken er under urene - tegn derefter de rigtige visere.

12:30

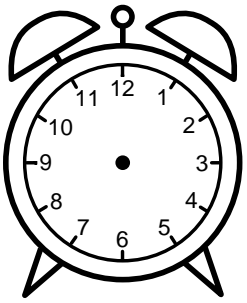

04:30

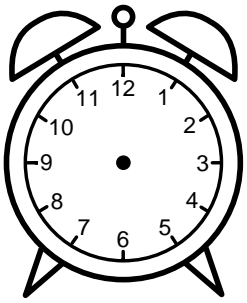

07:30

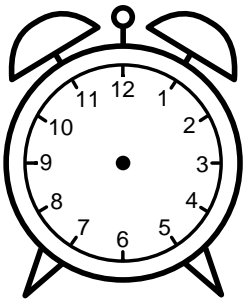

05:30

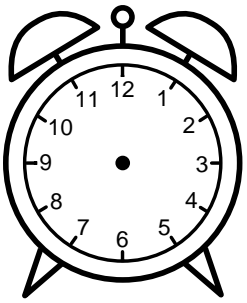

10:30

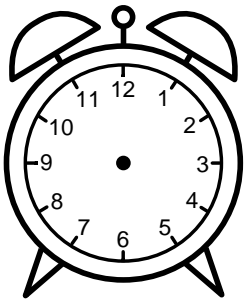

01:30

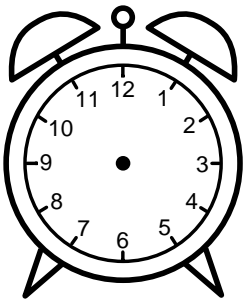

07:30

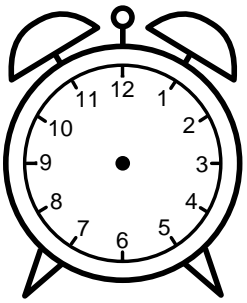

02:30

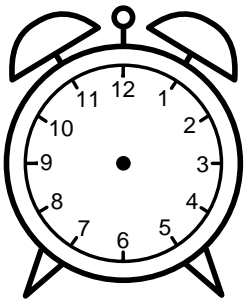

09:30

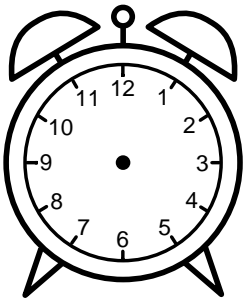

08:30

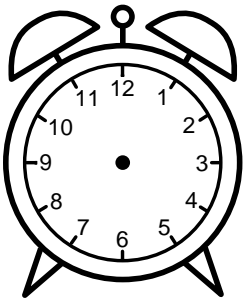

11:30

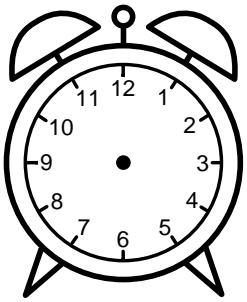

03:30

Hvad er klokken? Navn:_____ Klasse:_____

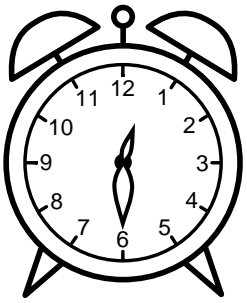

Se hvad klokken er under urene - tegn derefter de rigtige visere.

12:30

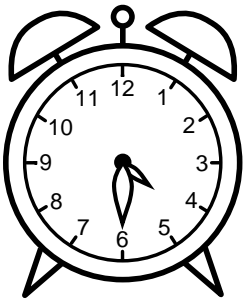

04:30

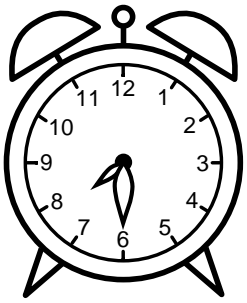

07:30

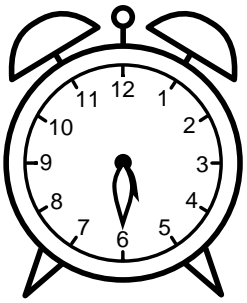

05:30

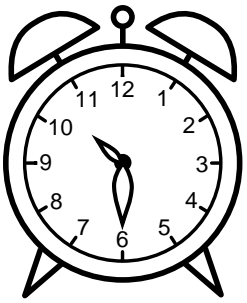

10:30

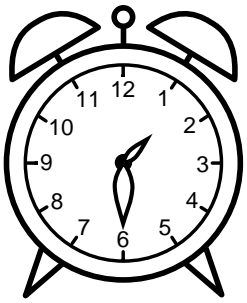

01:30

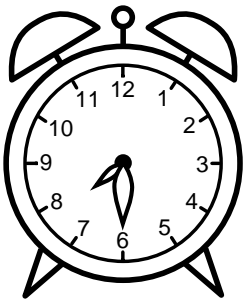

07:30

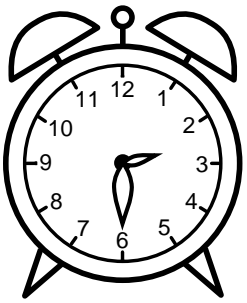

02:30

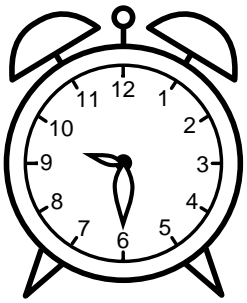

09:30

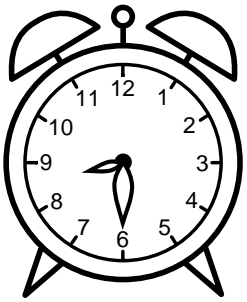

08:30

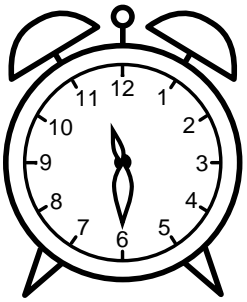

11:30

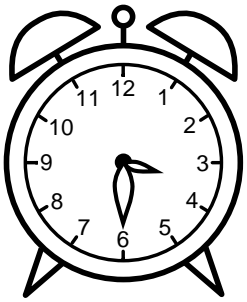

03:30