Hvad er klokken? Navn:_____ Klasse:_____

Se hvad klokken er under urene - tegn derefter de rigtige visere.

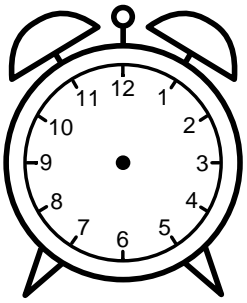

08:45

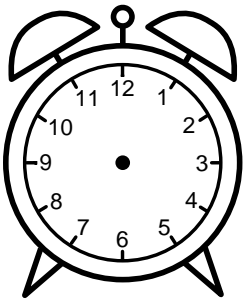

10:15

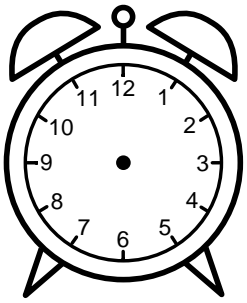

02:15

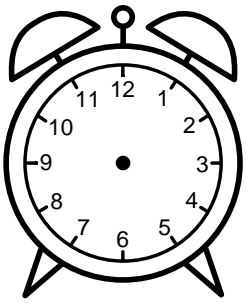

01:15

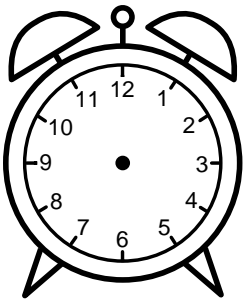

12:15

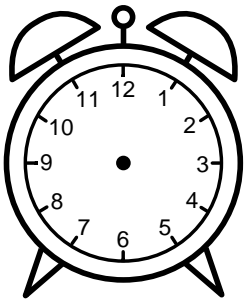

04:15

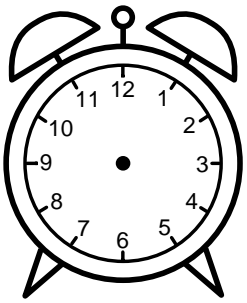

07:15

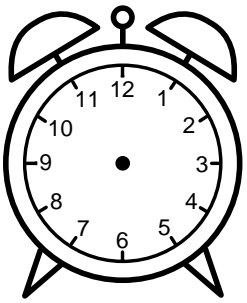

09:45

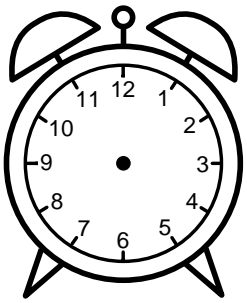

06:45

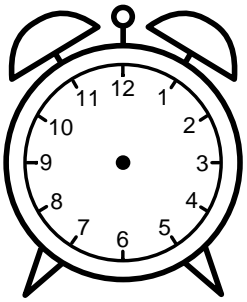

09:15

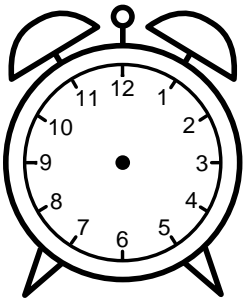

03:15

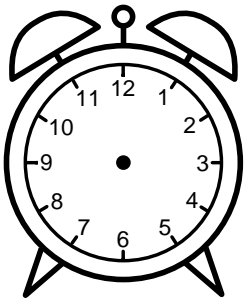

04:45

Hvad er klokken? Navn:_____ Klasse:_____

Se hvad klokken er under urene - tegn derefter de rigtige visere.

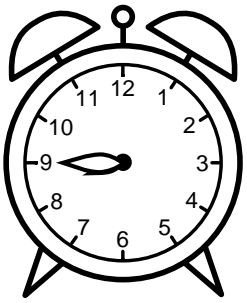

08:45

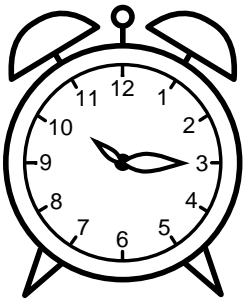

10:15

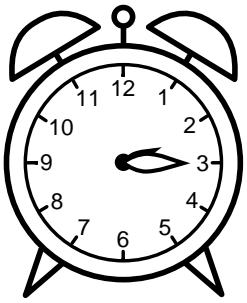

02:15

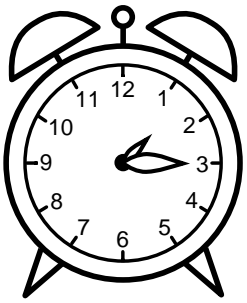

01:15

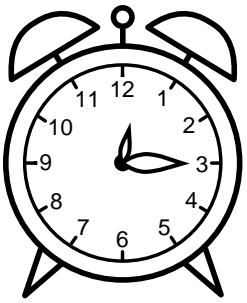

12:15

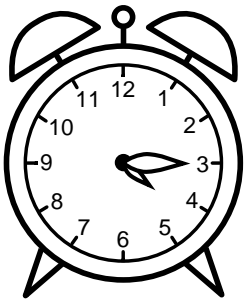

04:15

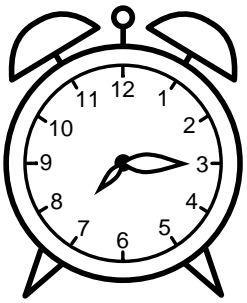

07:15

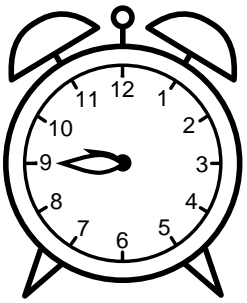

09:45

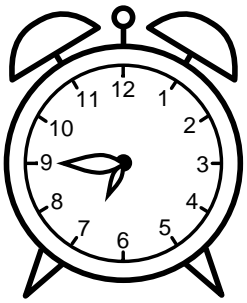

06:45

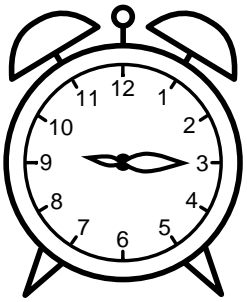

09:15

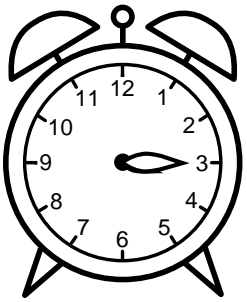

03:15

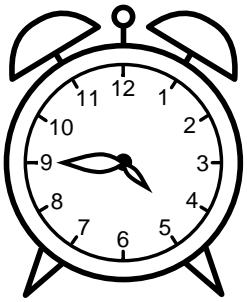

04:45