Hvad er klokken? Navn:_____ Klasse:_____

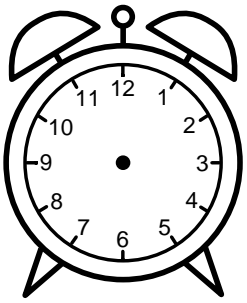

Se hvad klokken er under urene - tegn derefter de rigtige visere.

05:45

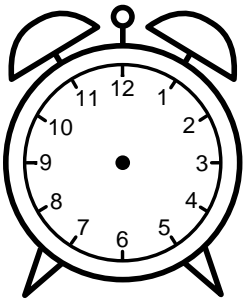

08:30

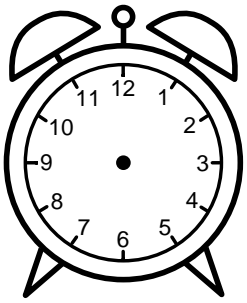

01:30

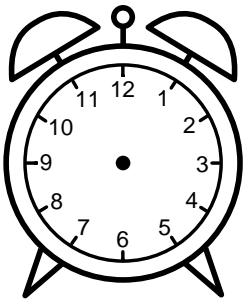

01:00

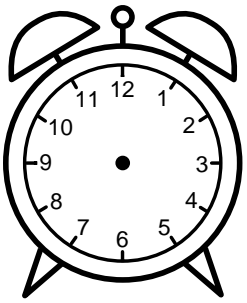

12:30

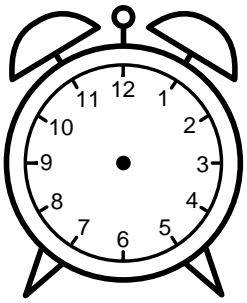

04:45

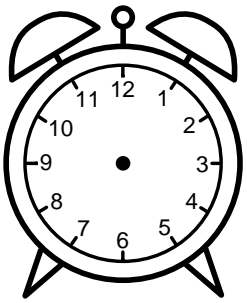

10:45

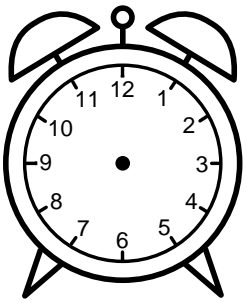

02:30

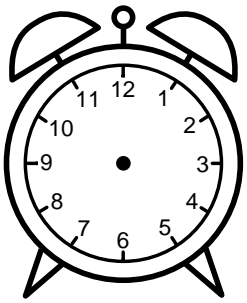

09:30

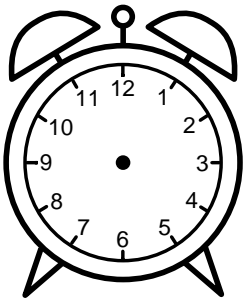

03:30

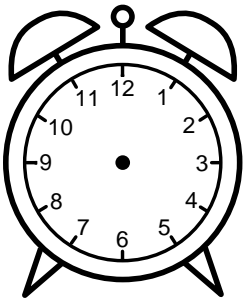

07:45

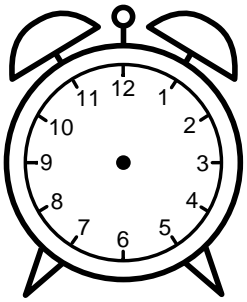

05:00

Hvad er klokken? Navn:_____ Klasse:_____

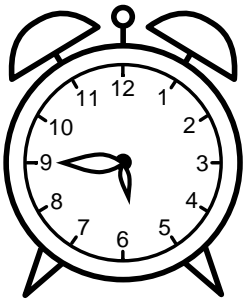

Se hvad klokken er under urene - tegn derefter de rigtige visere.

05:45

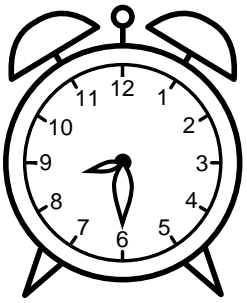

08:30

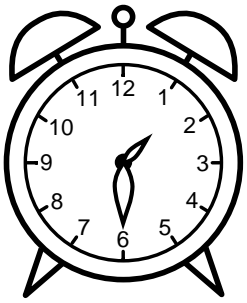

01:30

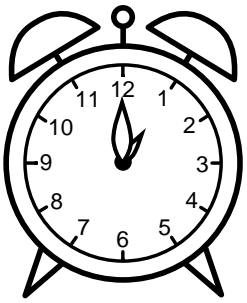

01:00

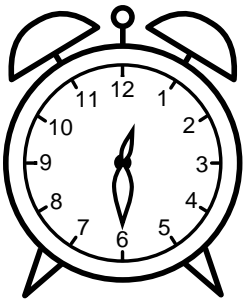

12:30

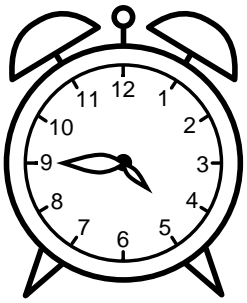

04:45

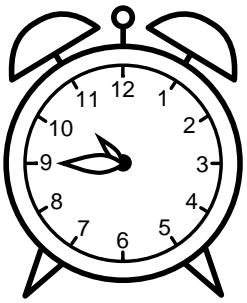

10:45

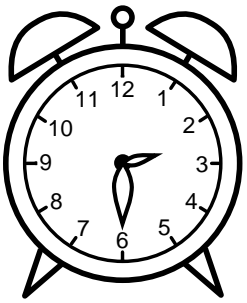

02:30

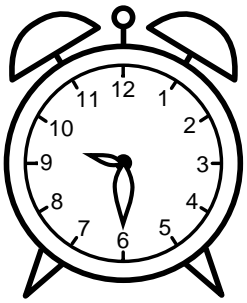

09:30

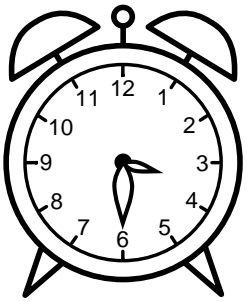

03:30

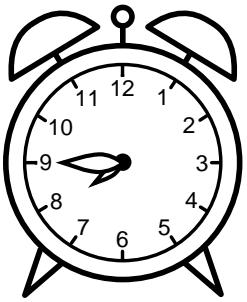

07:45

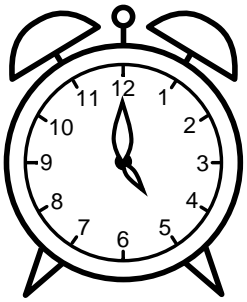

05:00