Hvad er klokken? Navn:_____ Klasse:_____

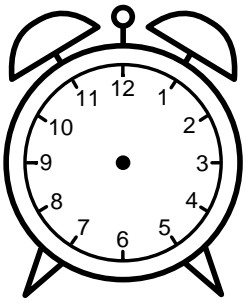

Se hvad klokken er under urene - tegn derefter de rigtige visere.

10:45

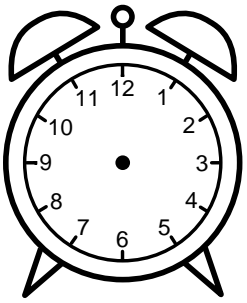

11:15

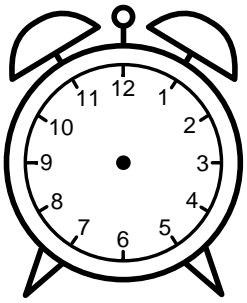

04:45

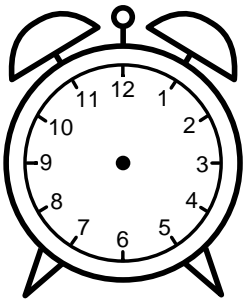

12:15

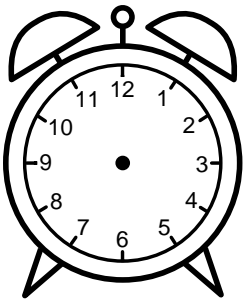

02:15

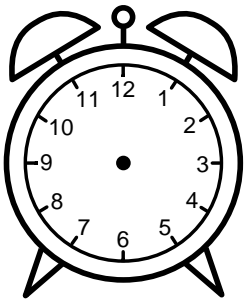

09:45

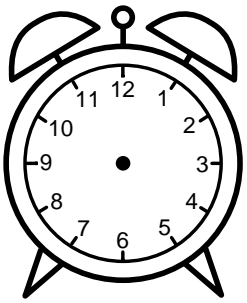

08:45

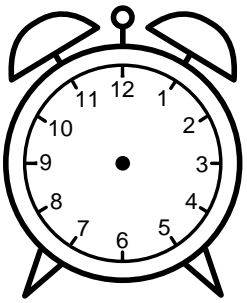

11:45

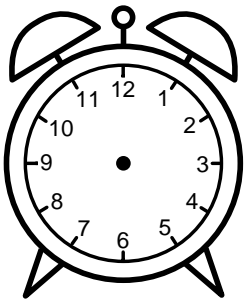

12:45

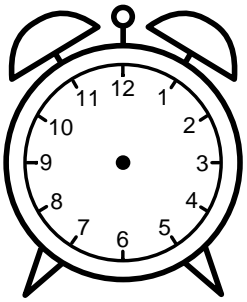

03:45

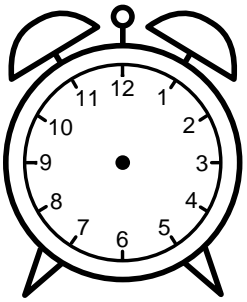

10:15

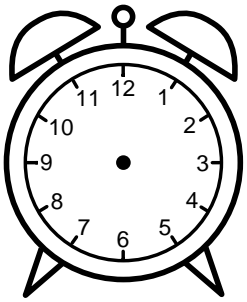

02:45

Hvad er klokken? Navn:_____ Klasse:_____

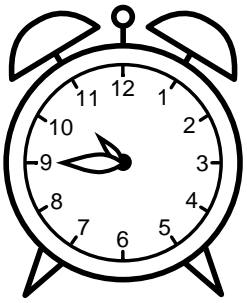

Se hvad klokken er under urene - tegn derefter de rigtige visere.

10:45

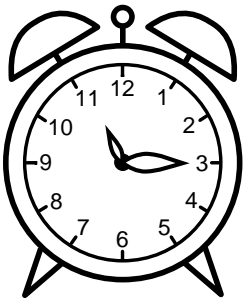

11:15

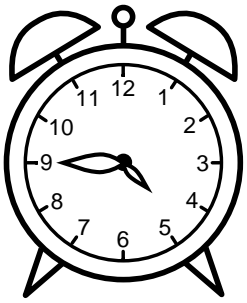

04:45

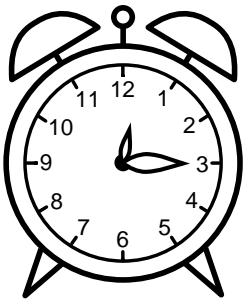

12:15

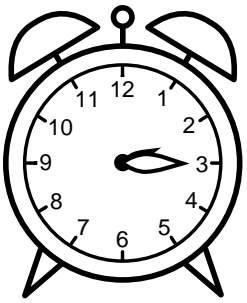

02:15

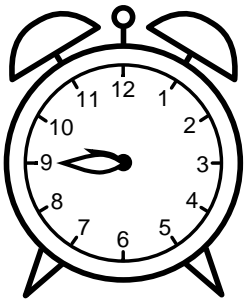

09:45

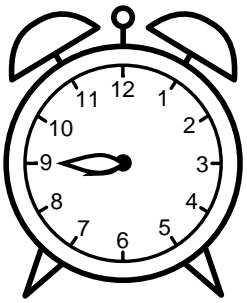

08:45

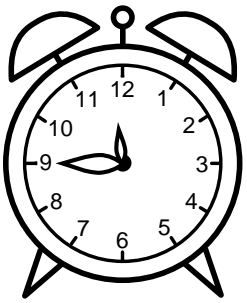

11:45

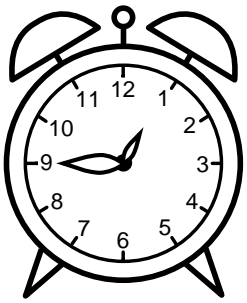

12:45

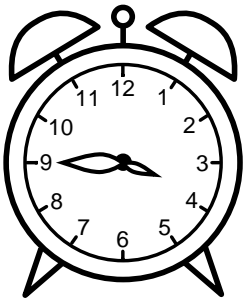

03:45

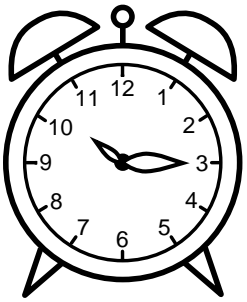

10:15

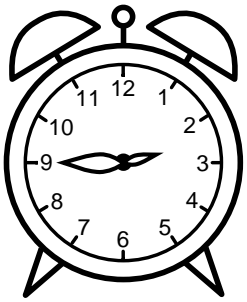

02:45