Hvad er klokken? Navn:_____ Klasse:_____

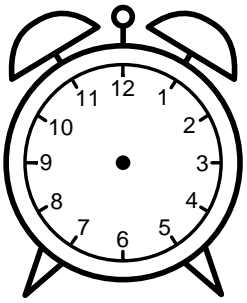

Se hvad klokken er under urene - tegn derefter de rigtige visere.

04:00

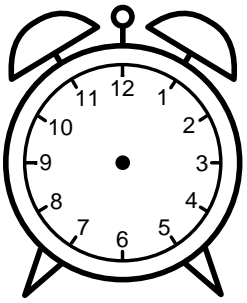

05:30

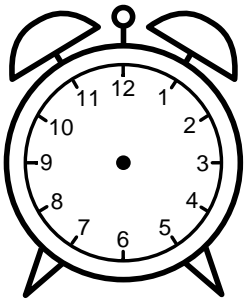

10:30

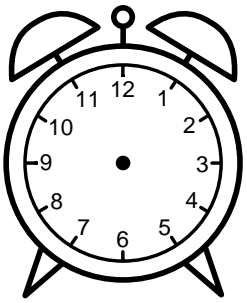

05:00

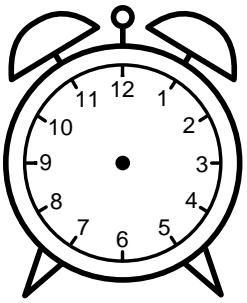

08:00

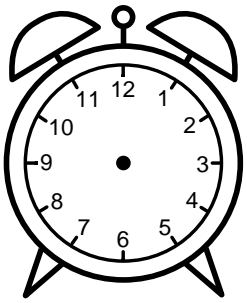

11:00

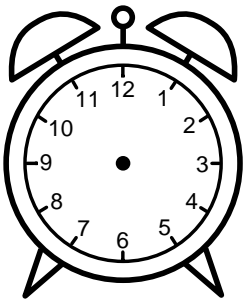

02:30

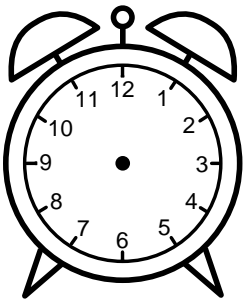

03:00

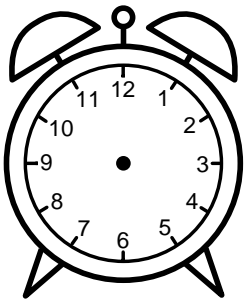

12:30

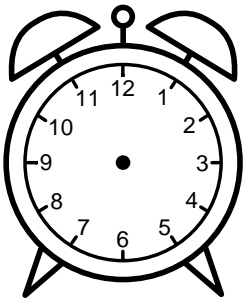

01:00

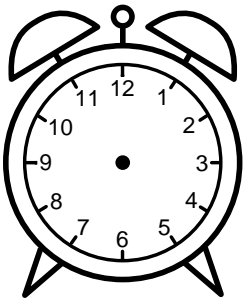

03:30

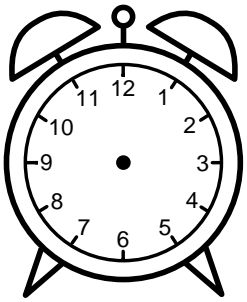

06:00

Hvad er klokken? Navn:_____ Klasse:_____

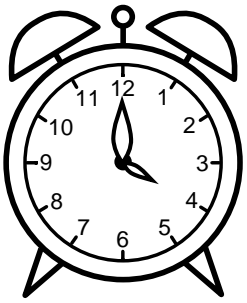

Se hvad klokken er under urene - tegn derefter de rigtige visere.

04:00

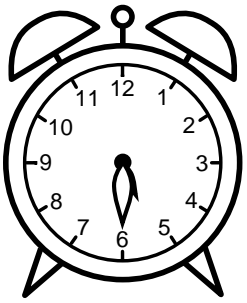

05:30

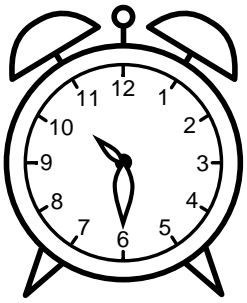

10:30

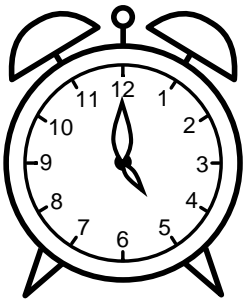

05:00

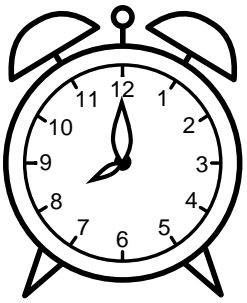

08:00

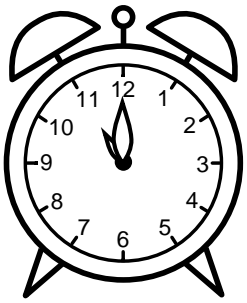

11:00

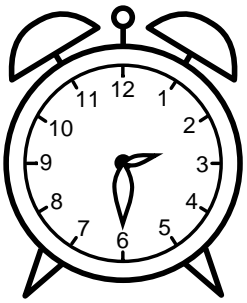

02:30

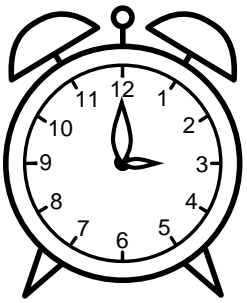

03:00

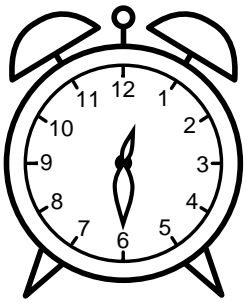

12:30

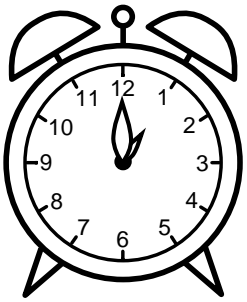

01:00

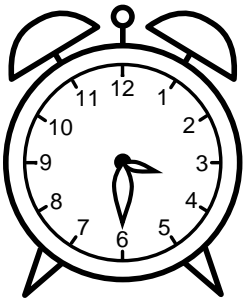

03:30

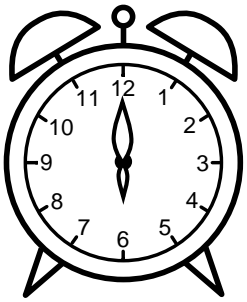

06:00