Hvad er klokken? Navn:_____ Klasse:_____

Se hvad klokken er under urene - tegn derefter de rigtige visere.

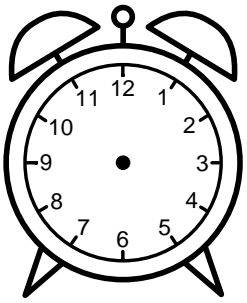

01:00

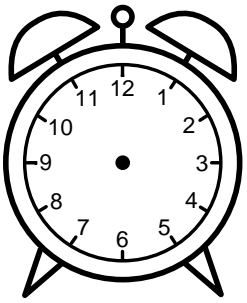

02:00

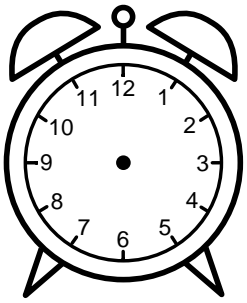

08:00

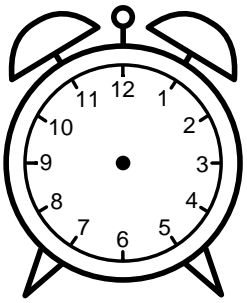

06:00

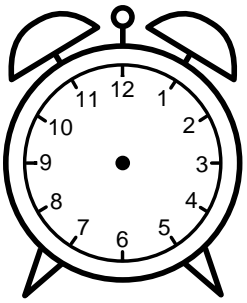

12:00

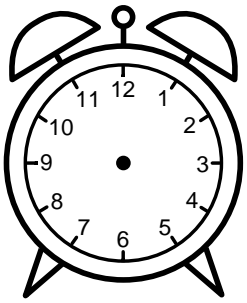

11:00

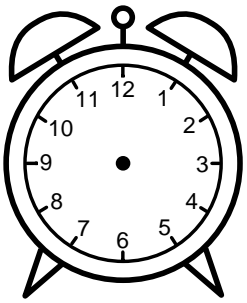

04:00

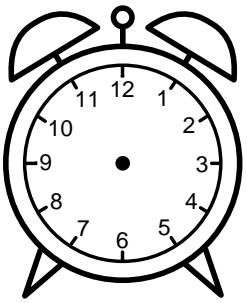

07:00

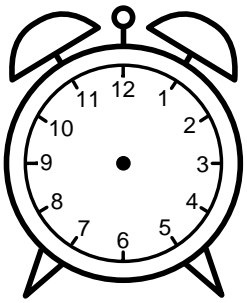

10:00

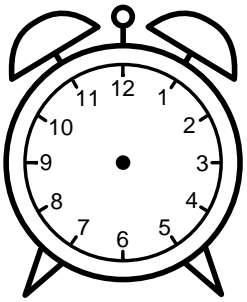

09:00

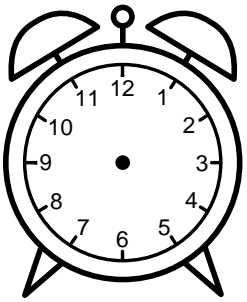

05:00

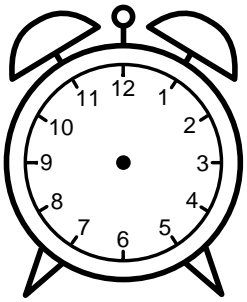

03:00

Hvad er klokken? Navn:_____ Klasse:_____

Se hvad klokken er under urene - tegn derefter de rigtige visere.

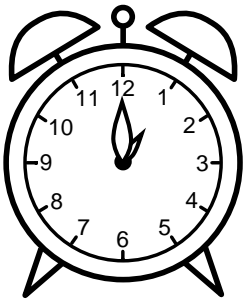

01:00

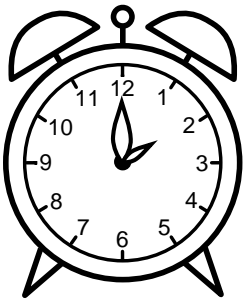

02:00

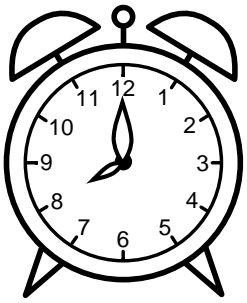

08:00

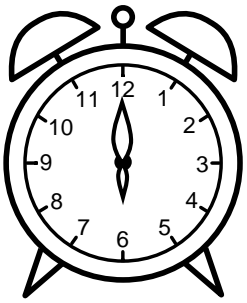

06:00

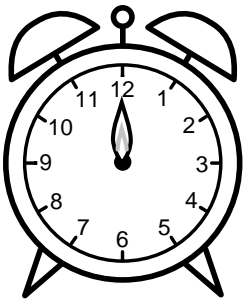

12:00

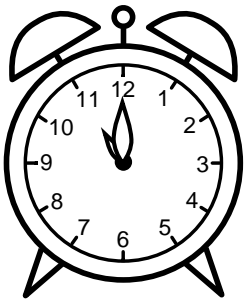

11:00

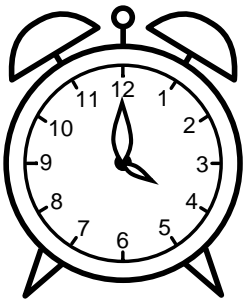

04:00

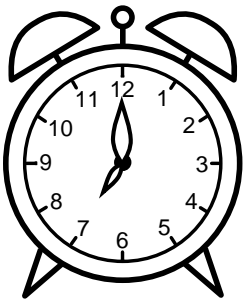

07:00

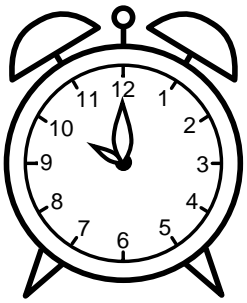

10:00

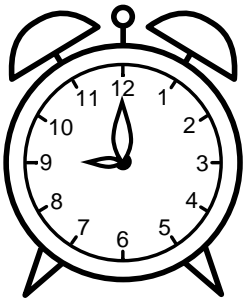

09:00

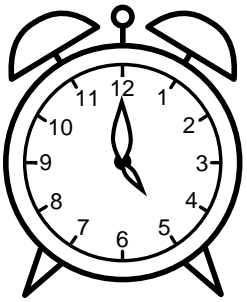

05:00

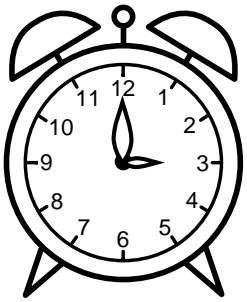

03:00