Hvad er klokken? Navn:_____ Klasse:_____

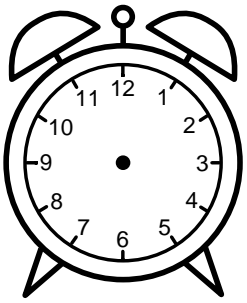

Se hvad klokken er under urene - tegn derefter de rigtige visere.

08:45

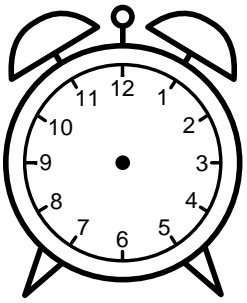

09:00

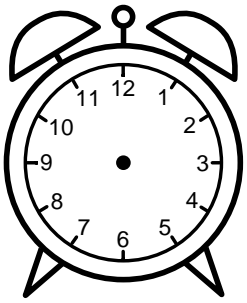

02:45

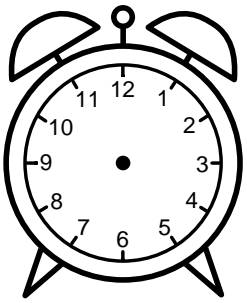

09:30

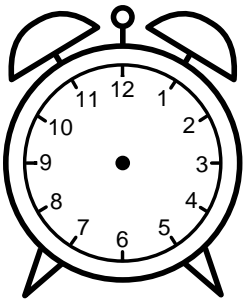

01:15

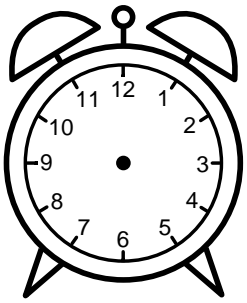

01:30

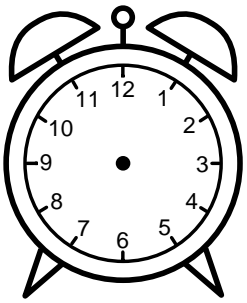

03:15

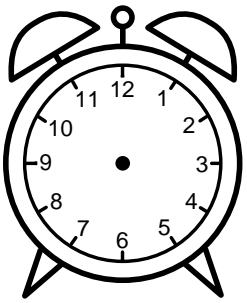

05:30

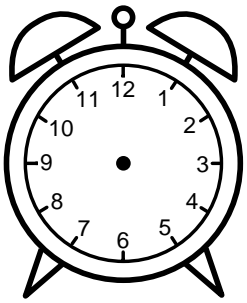

03:45

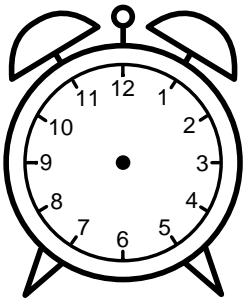

10:00

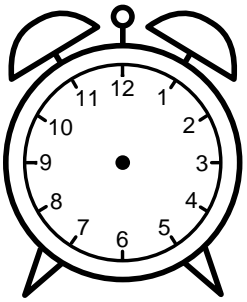

06:00

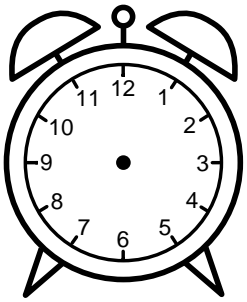

07:30

Hvad er klokken? Navn:_____ Klasse:_____

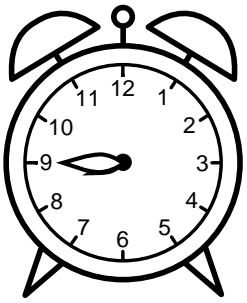

Se hvad klokken er under urene - tegn derefter de rigtige visere.

08:45

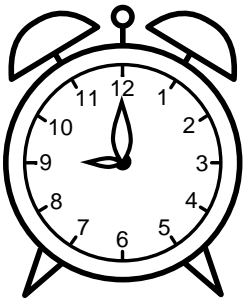

09:00

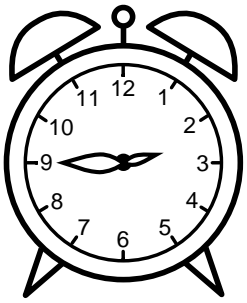

02:45

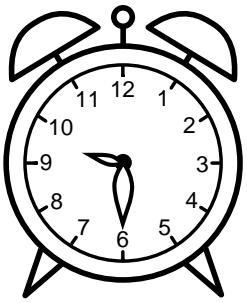

09:30

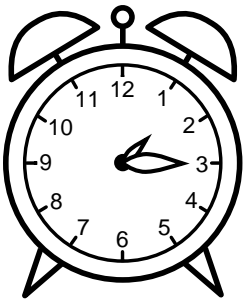

01:15

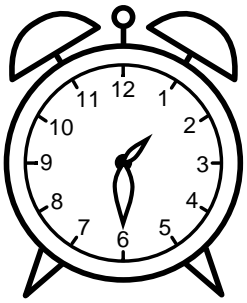

01:30

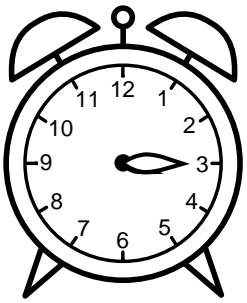

03:15

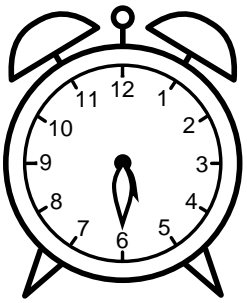

05:30

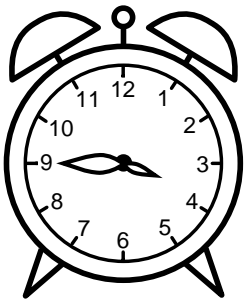

03:45

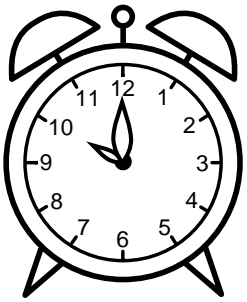

10:00

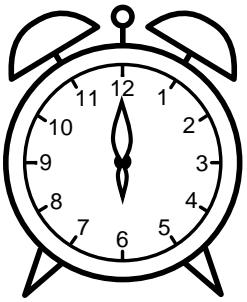

06:00

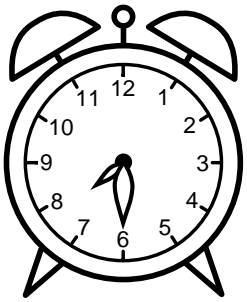

07:30