Hvad er klokken? Navn:_____ Klasse:_____

Se hvad klokken er under urene - tegn derefter de rigtige visere.

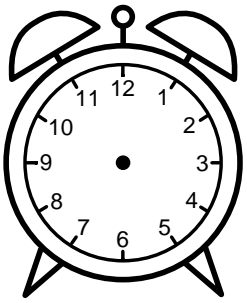

04:45

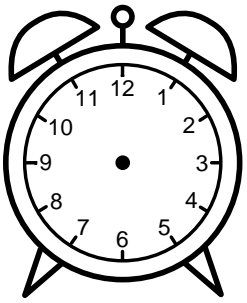

03:15

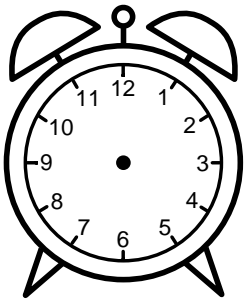

07:15

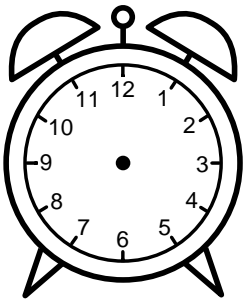

03:45

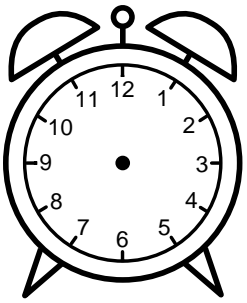

05:15

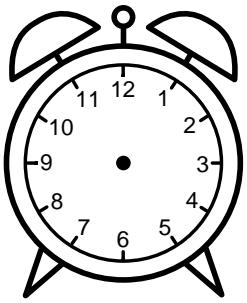

05:45

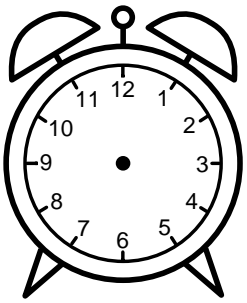

04:15

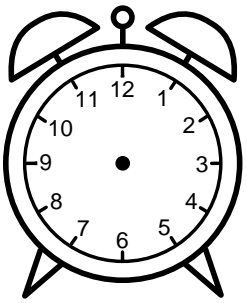

09:45

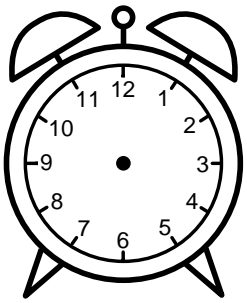

06:15

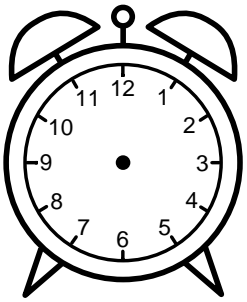

12:15

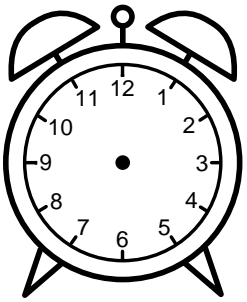

01:45

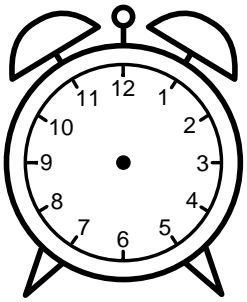

06:45

Hvad er klokken? Navn:_____ Klasse:_____

Se hvad klokken er under urene - tegn derefter de rigtige visere.

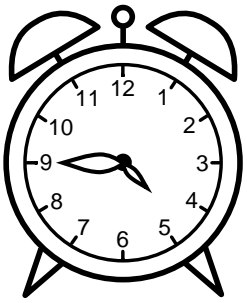

04:45

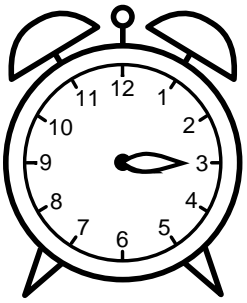

03:15

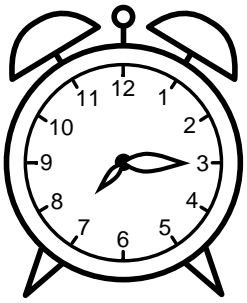

07:15

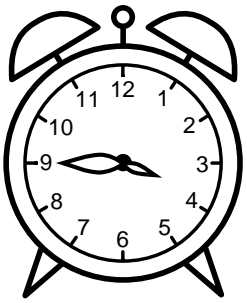

03:45

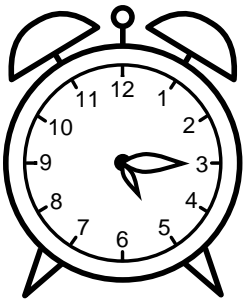

05:15

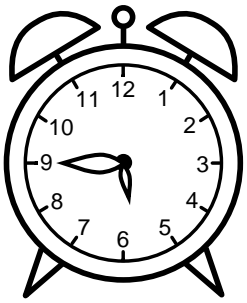

05:45

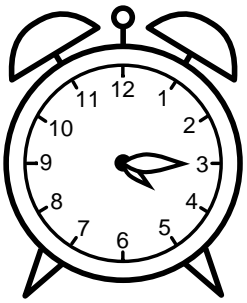

04:15

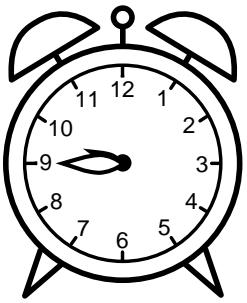

09:45

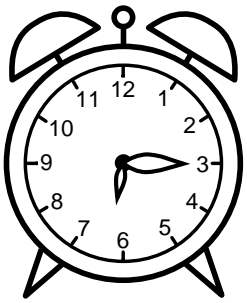

06:15

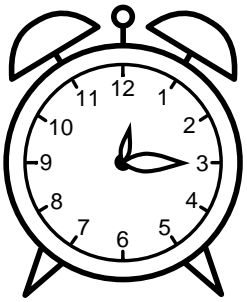

12:15

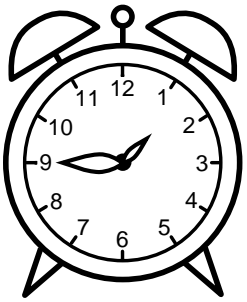

01:45

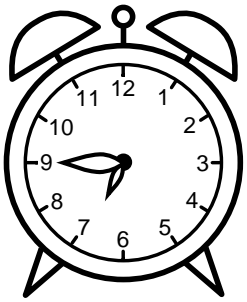

06:45