Hvad er klokken? Navn:_____ Klasse:_____

Se hvad klokken er under urene - tegn derefter de rigtige visere.

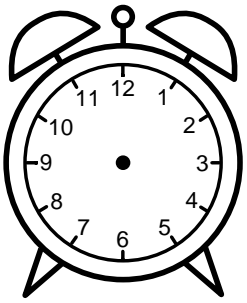

07:45

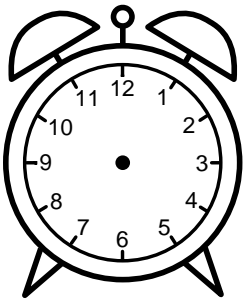

03:45

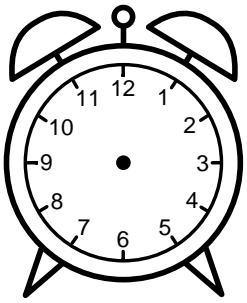

05:15

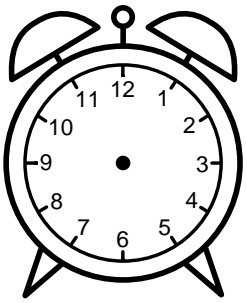

12:45

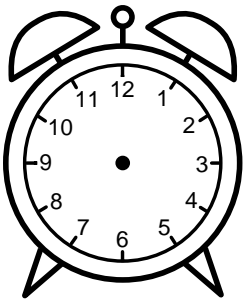

05:45

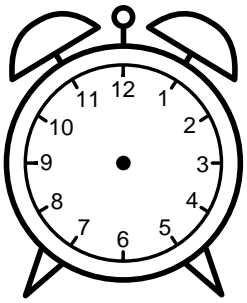

12:15

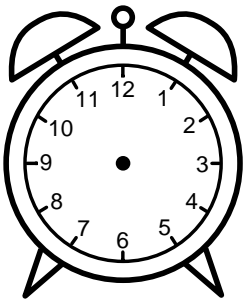

02:15

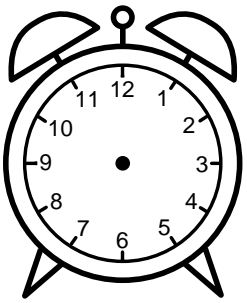

10:45

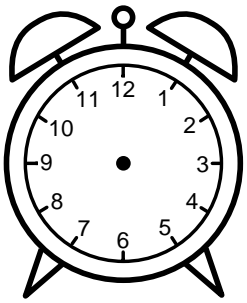

04:15

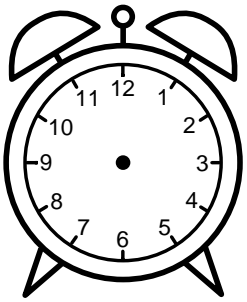

11:45

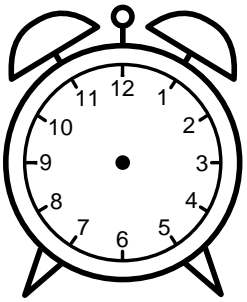

09:45

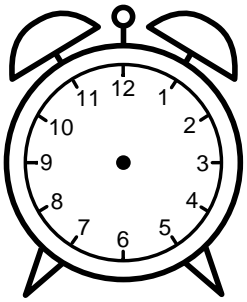

11:15

Hvad er klokken? Navn:_____ Klasse:_____

Se hvad klokken er under urene - tegn derefter de rigtige visere.

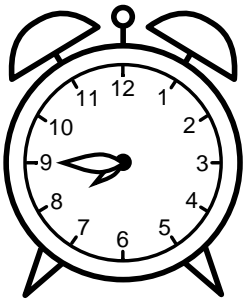

07:45

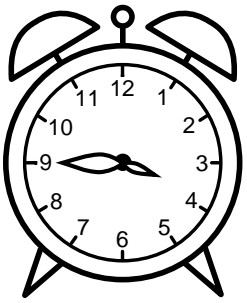

03:45

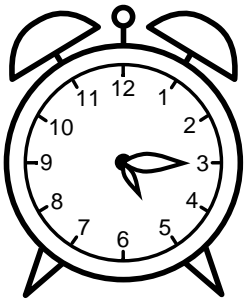

05:15

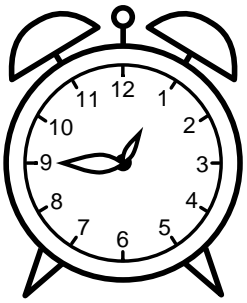

12:45

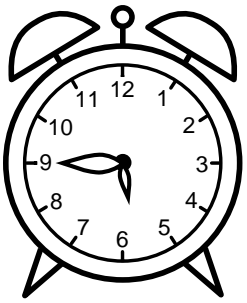

05:45

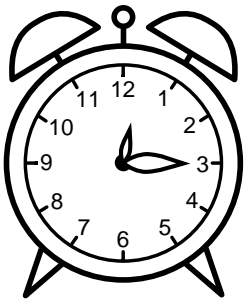

12:15

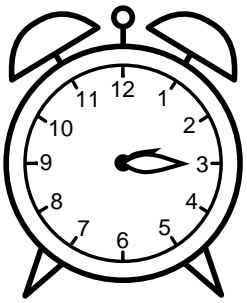

02:15

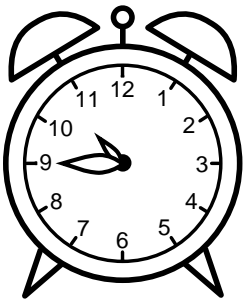

10:45

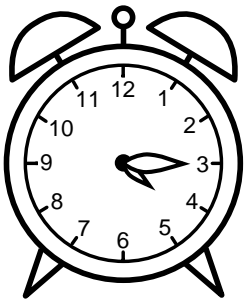

04:15

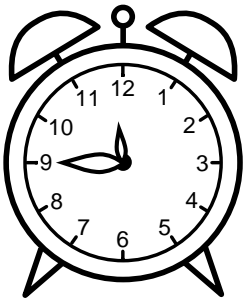

11:45

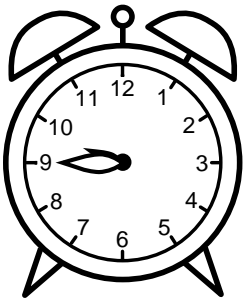

09:45

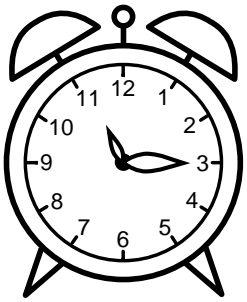

11:15