Hvad er klokken? Navn:_____ Klasse:_____

Se hvad klokken er under urene - tegn derefter de rigtige visere.

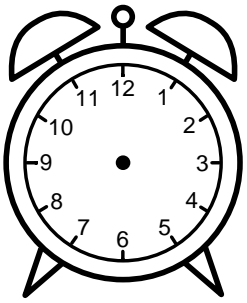

11:45

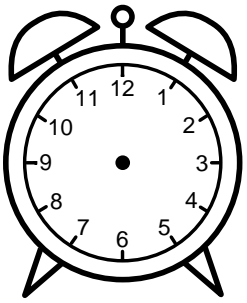

08:15

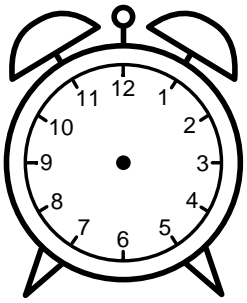

09:15

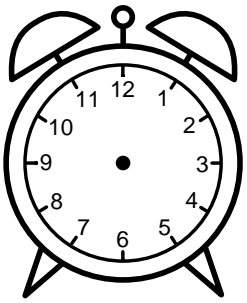

04:45

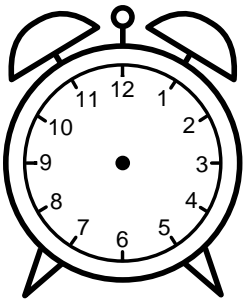

12:15

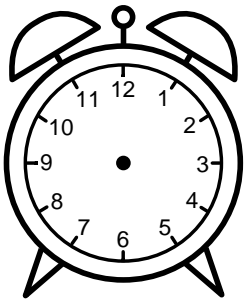

09:45

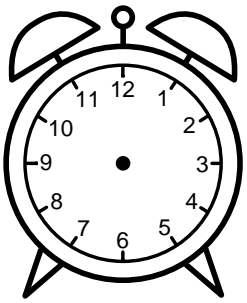

02:45

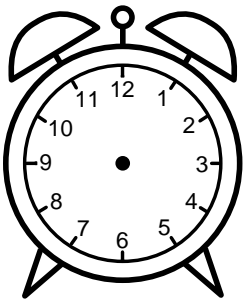

07:45

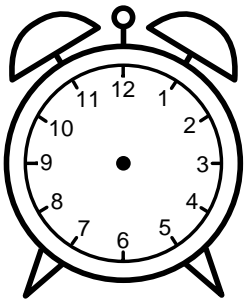

10:45

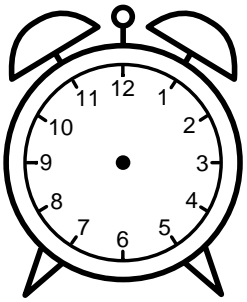

01:15

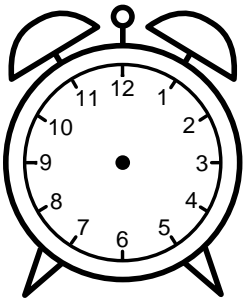

10:15

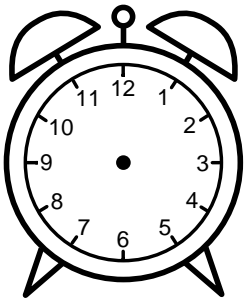

06:45

Hvad er klokken? Navn:_____ Klasse:_____

Se hvad klokken er under urene - tegn derefter de rigtige visere.

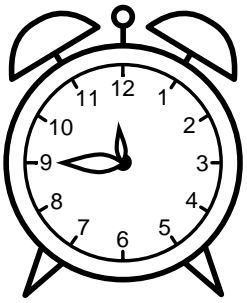

11:45

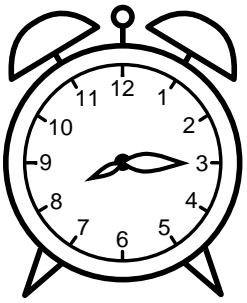

08:15

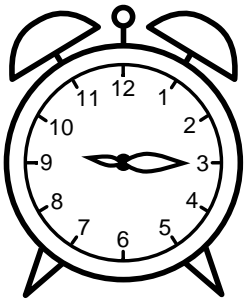

09:15

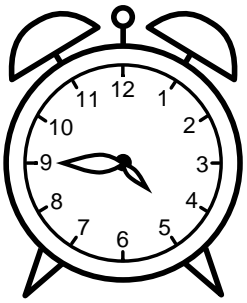

04:45

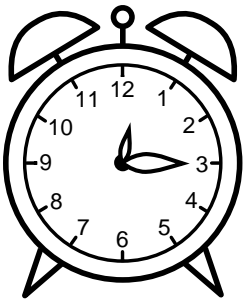

12:15

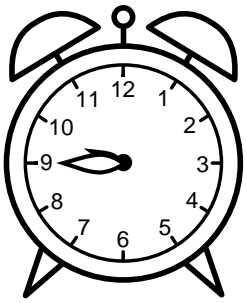

09:45

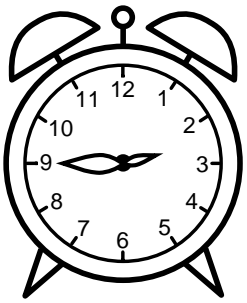

02:45

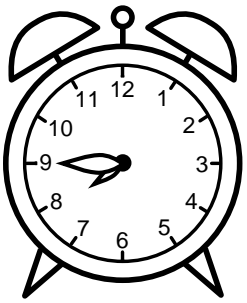

07:45

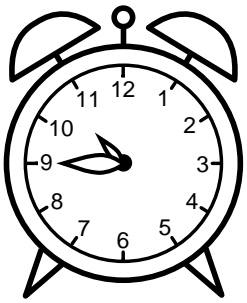

10:45

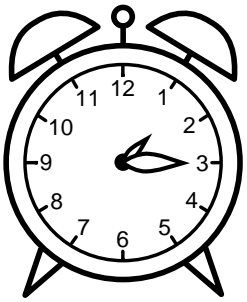

01:15

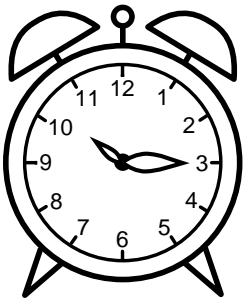

10:15

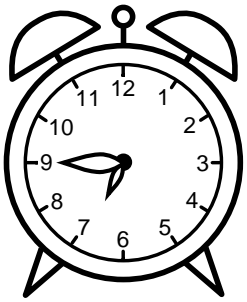

06:45