Hvad er klokken? Navn:_____ Klasse:_____

Se hvad klokken er under urene - tegn derefter de rigtige visere.

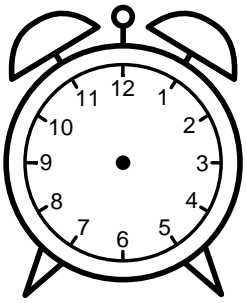

07:30

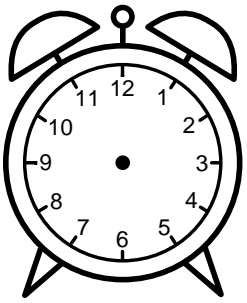

07:30

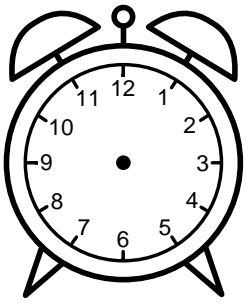

08:45

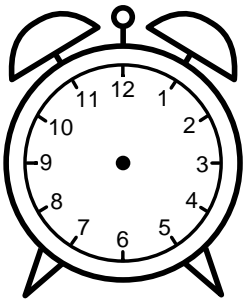

08:15

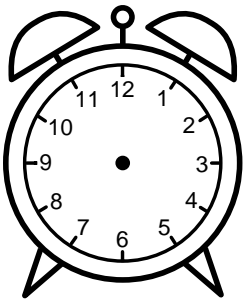

05:45

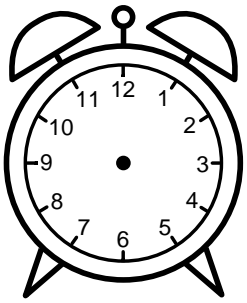

02:30

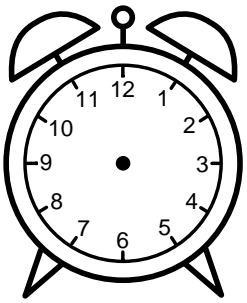

12:00

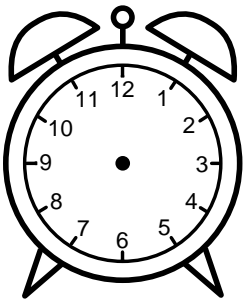

10:00

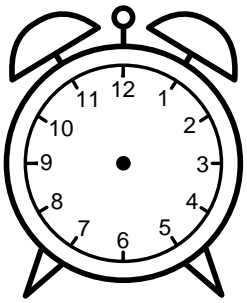

09:30

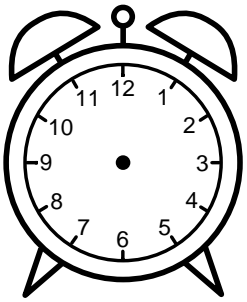

02:00

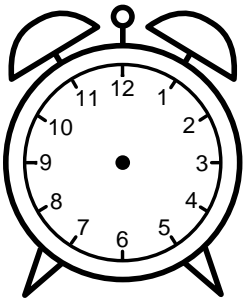

12:30

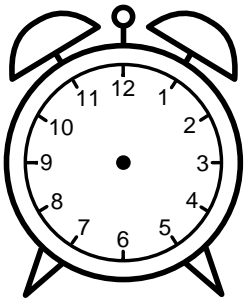

02:15

Hvad er klokken? Navn:_____ Klasse:_____

Se hvad klokken er under urene - tegn derefter de rigtige visere.

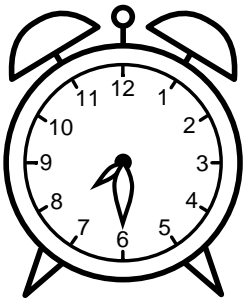

07:30

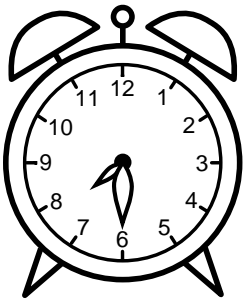

07:30

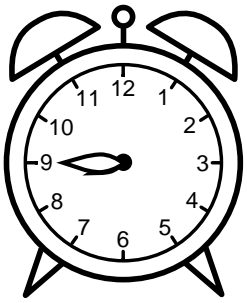

08:45

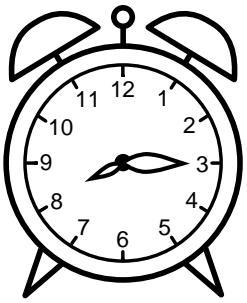

08:15

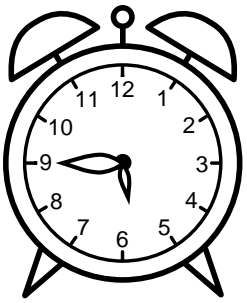

05:45

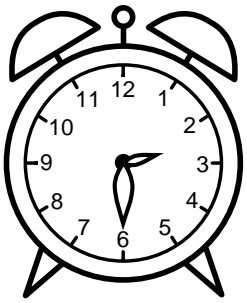

02:30

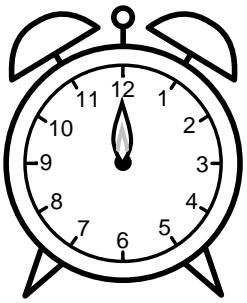

12:00

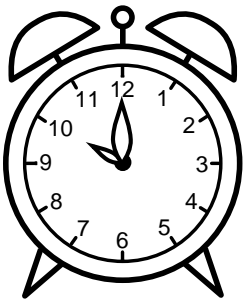

10:00

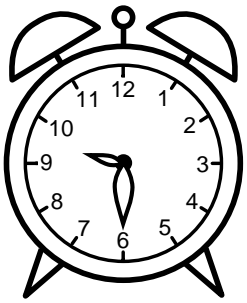

09:30

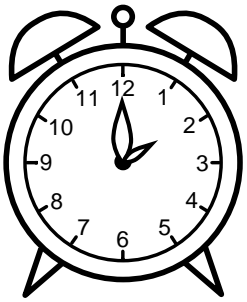

02:00

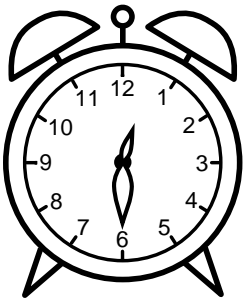

12:30

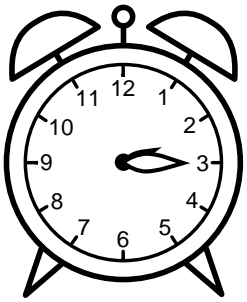

02:15