Hvad er klokken? Navn:_____ Klasse:_____

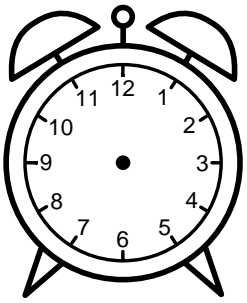

Se hvad klokken er under urene - tegn derefter de rigtige visere.

03:15

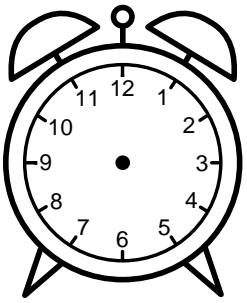

07:15

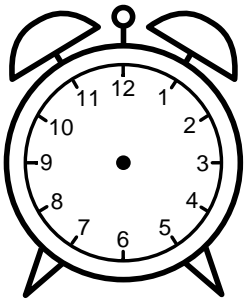

08:15

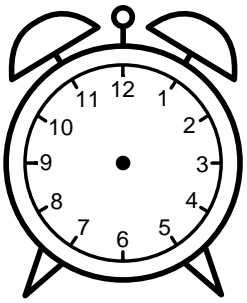

01:45

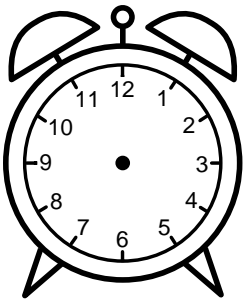

10:15

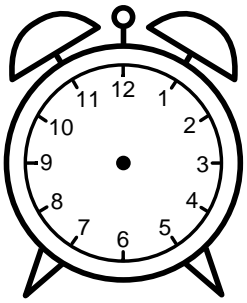

08:45

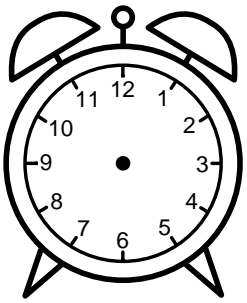

01:15

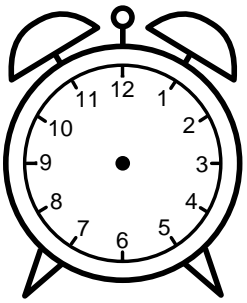

12:45

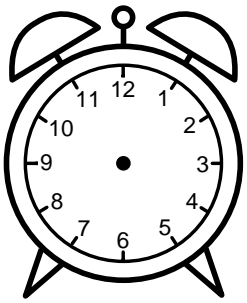

02:15

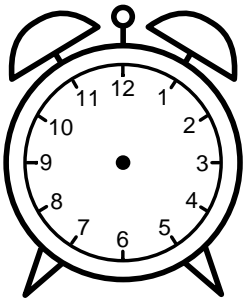

10:45

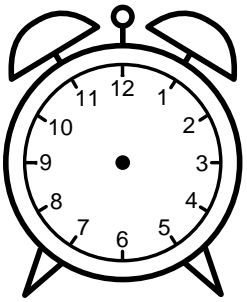

05:15

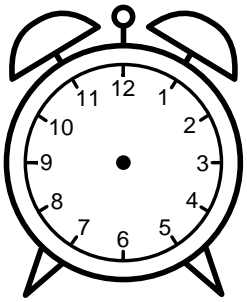

02:45

Hvad er klokken? Navn:_____ Klasse:_____

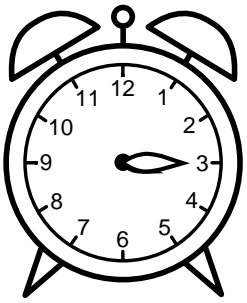

Se hvad klokken er under urene - tegn derefter de rigtige visere.

03:15

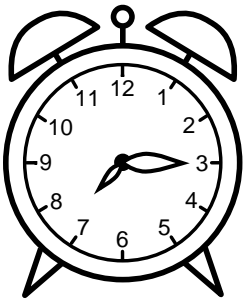

07:15

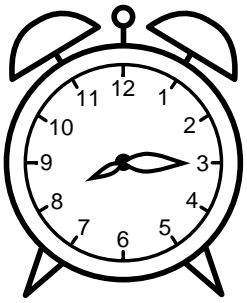

08:15

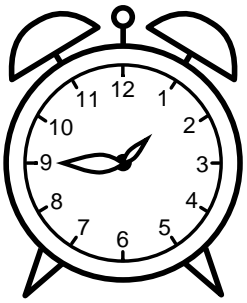

01:45

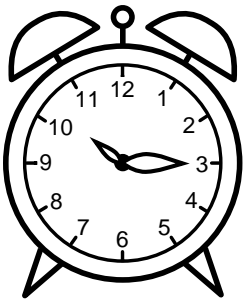

10:15

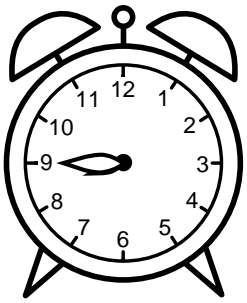

08:45

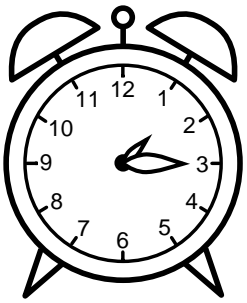

01:15

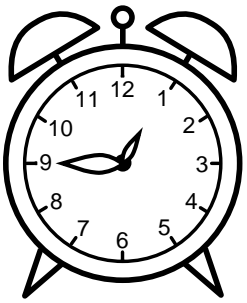

12:45

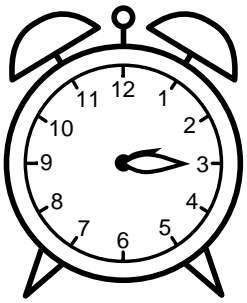

02:15

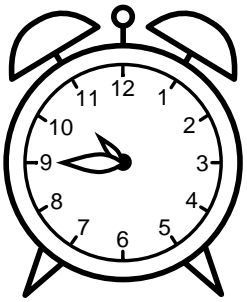

10:45

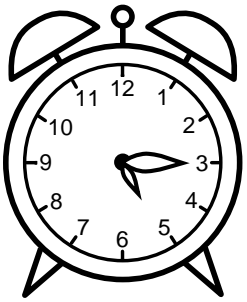

05:15

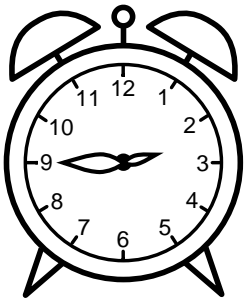

02:45