Hvad er klokken? Navn:_____ Klasse:_____

Se hvad klokken er under urene - tegn derefter de rigtige visere.

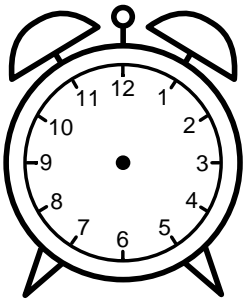

09:00

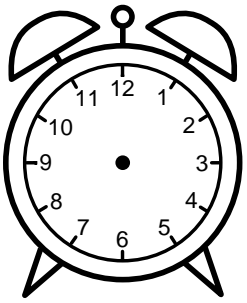

05:30

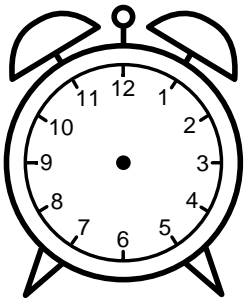

03:15

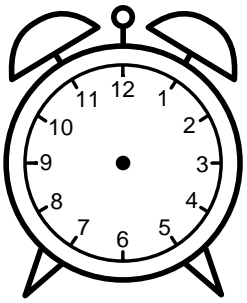

11:30

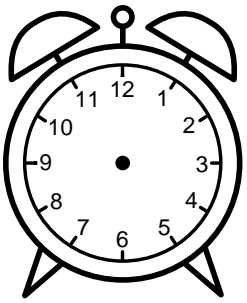

09:30

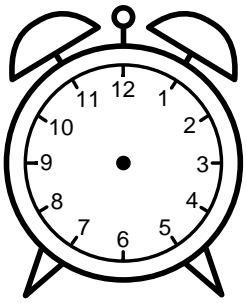

10:15

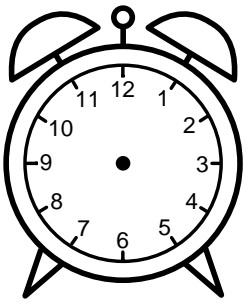

04:45

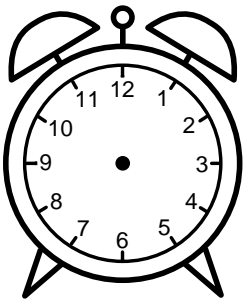

03:45

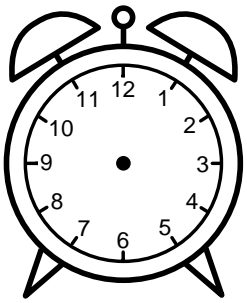

12:30

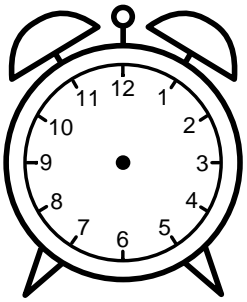

05:15

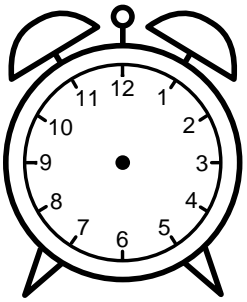

03:30

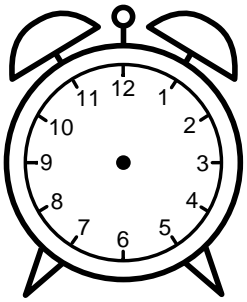

06:15

Hvad er klokken? Navn:_____ Klasse:_____

Se hvad klokken er under urene - tegn derefter de rigtige visere.

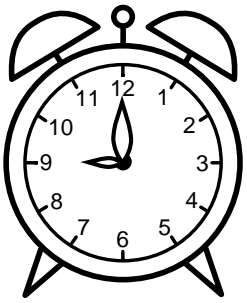

09:00

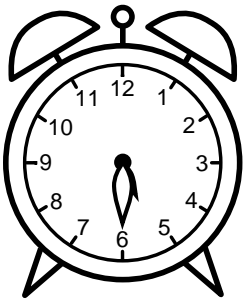

05:30

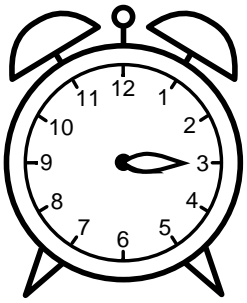

03:15

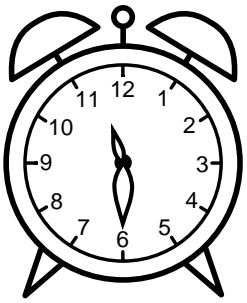

11:30

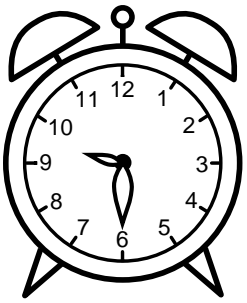

09:30

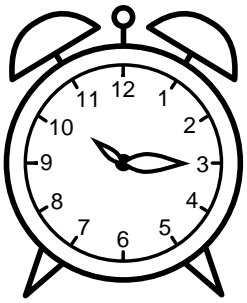

10:15

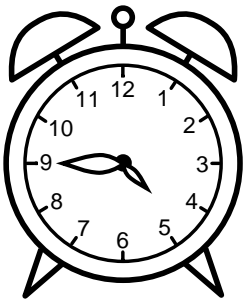

04:45

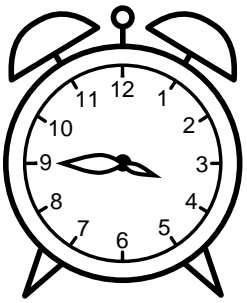

03:45

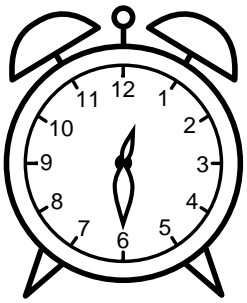

12:30

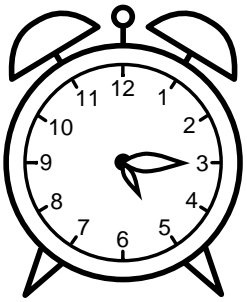

05:15

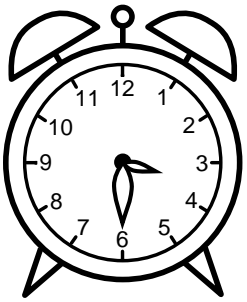

03:30

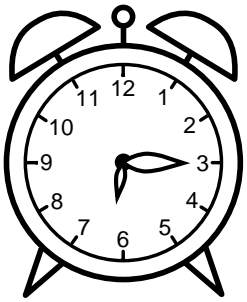

06:15